Name Date

COUNTING TO 10 SHEET 2

Count the spots on Newton the Number Newt.

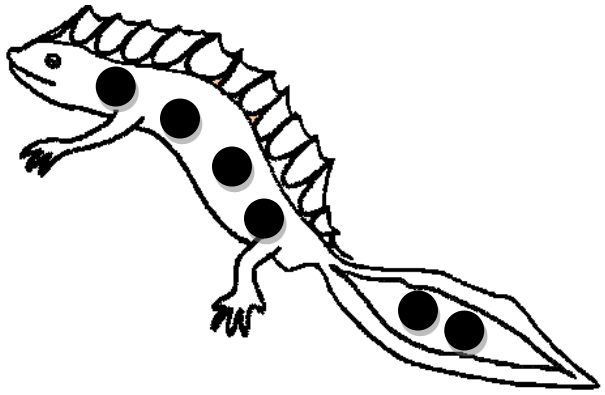

How many spots? ____

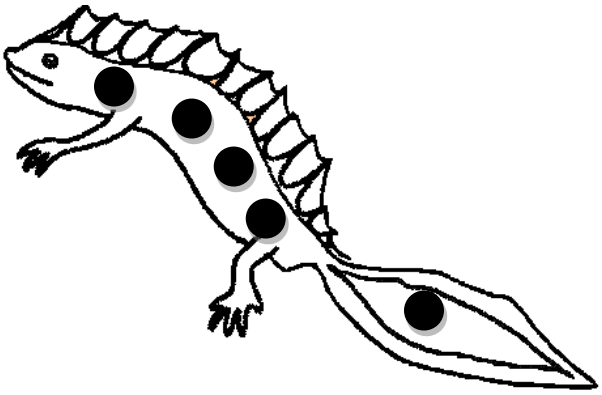

How many spots? ____

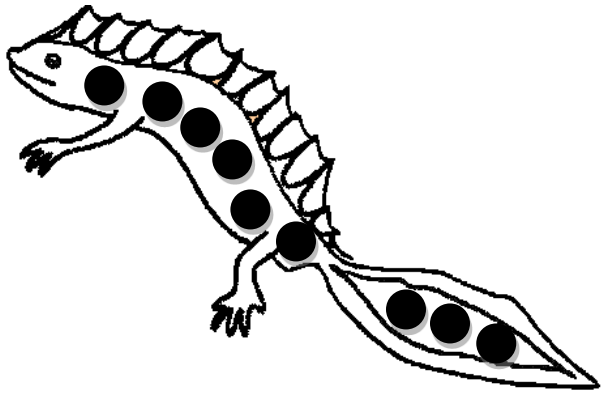

How many spots? ____

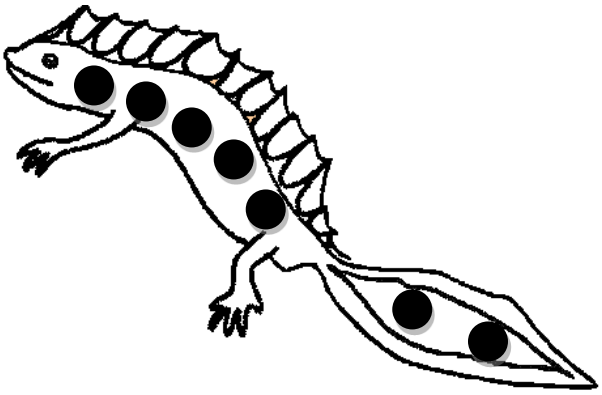

How many spots? ____

Name Date

COUNTING TO 10 SHEET 2 ANSWERS

Count the spots on Newton the Number Newt.

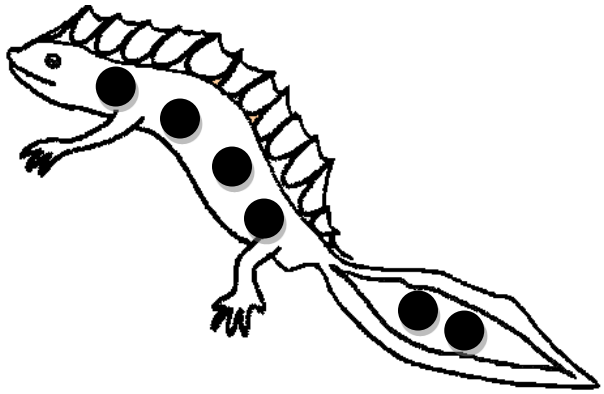

How many spots? 6

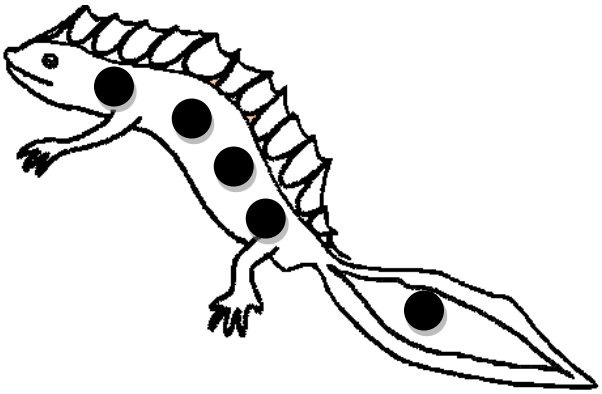

How many spots? 5

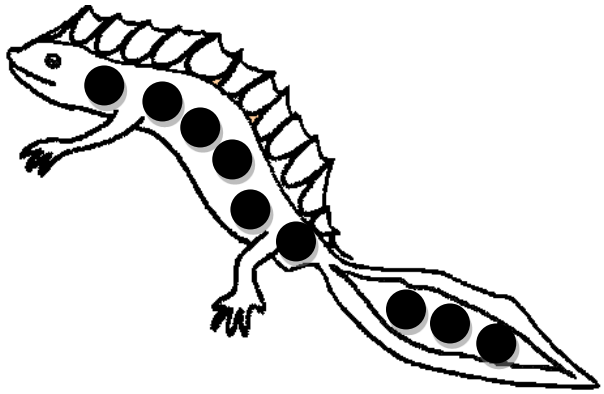

How many spots? 9

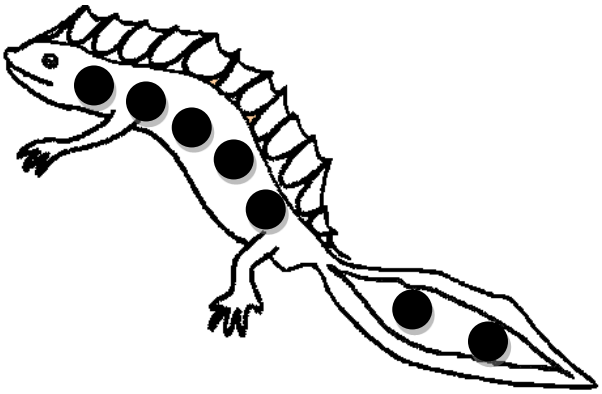

How many spots? 7