Name Date

COUNTING TO 10 SHEET 3

Help Captain Salamander to count the creatures.

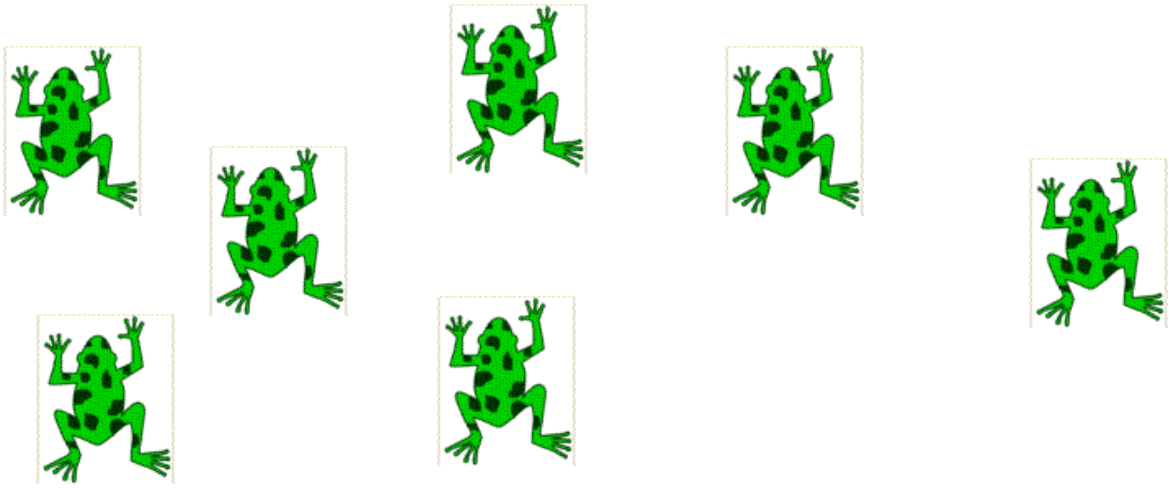

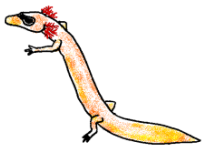

How many frogs? _____

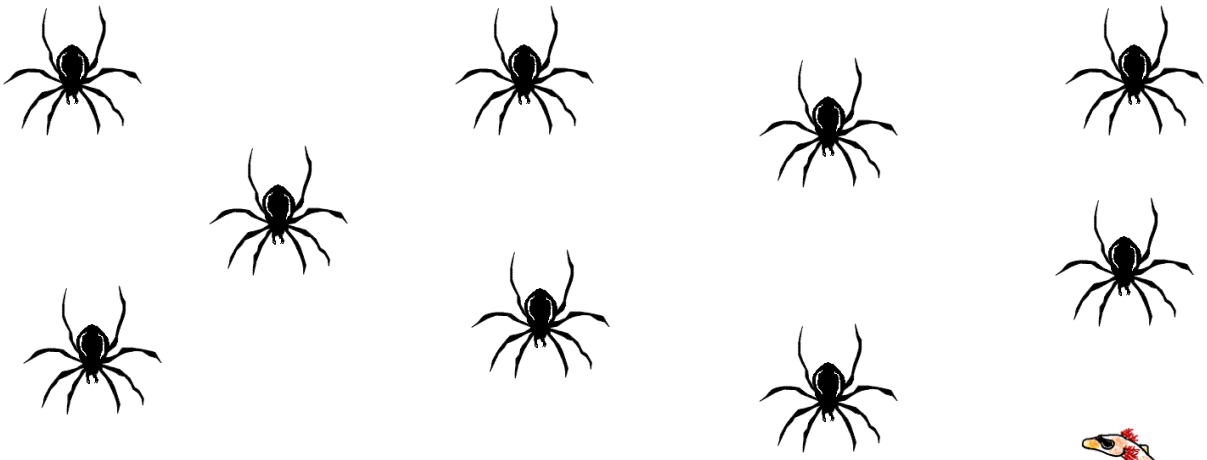

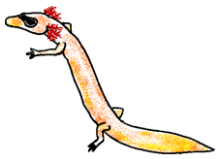

How many spiders? _____

Name Date

COUNTING TO 10 SHEET 3 ANSWERS

Help Captain Salamander to count the creatures.

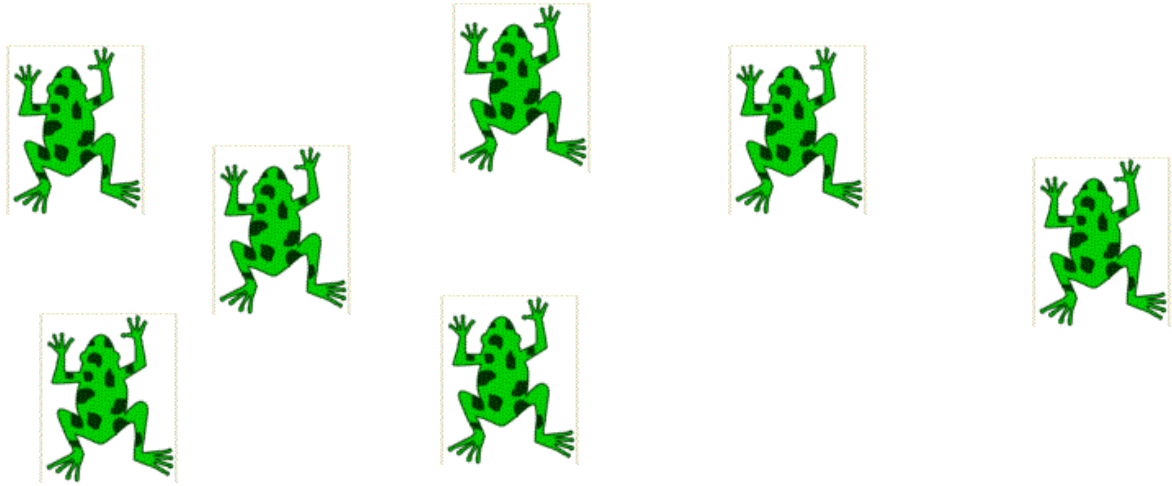

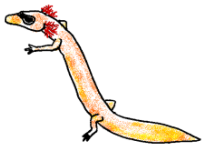

How many frogs? 7

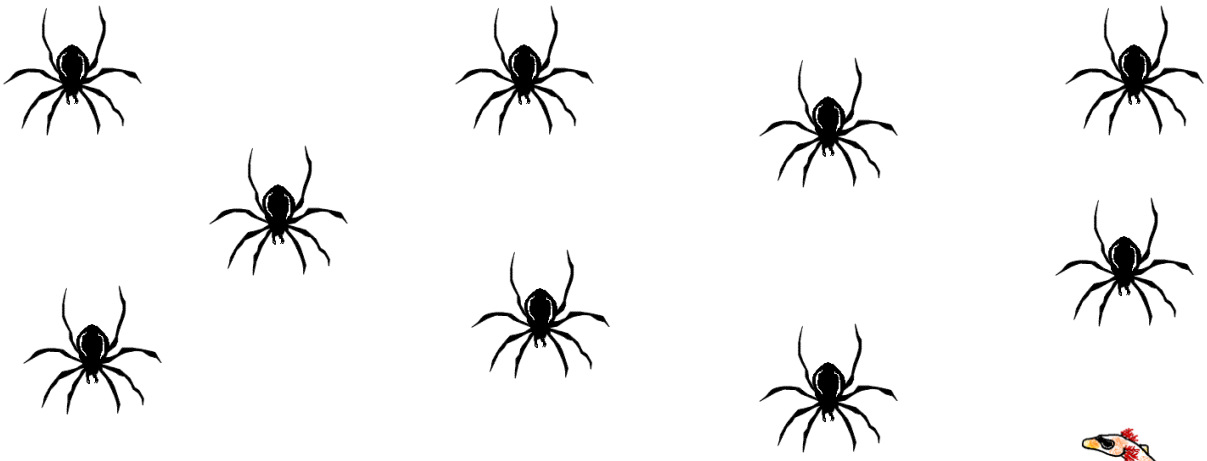

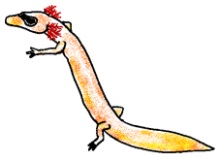

How many spiders? 9