Name Date

COUNTING TO 10 SHEET 4

Help Newton to count the creatures.

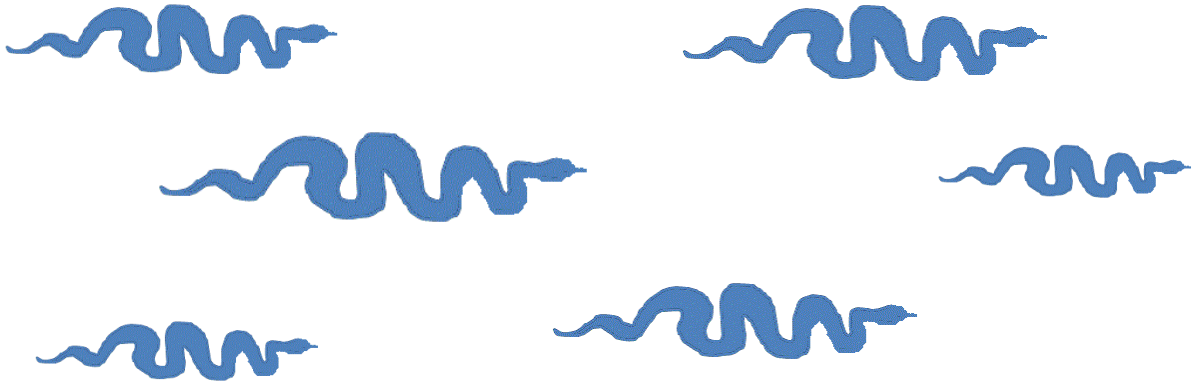

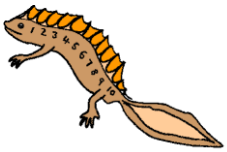

How many snakes? _____

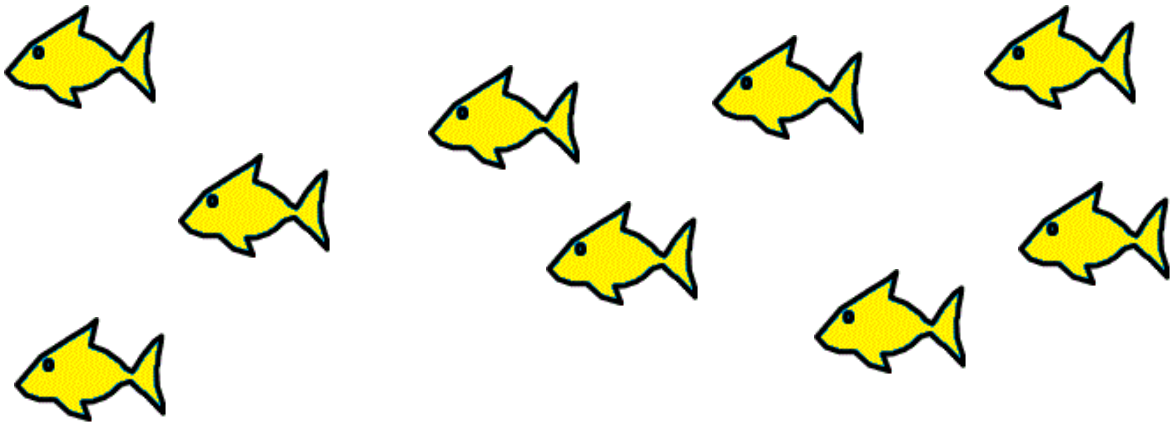

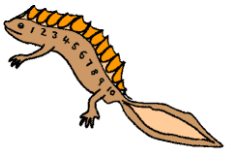

How many fish? _____

Name Date

COUNTING TO 10 SHEET 4 ANSWERS

Help Newton to count the creatures.

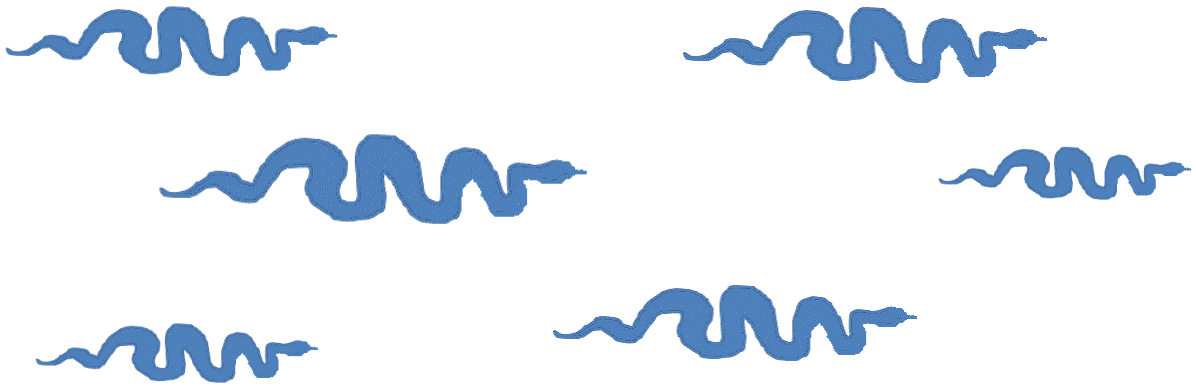

How many snakes? 6

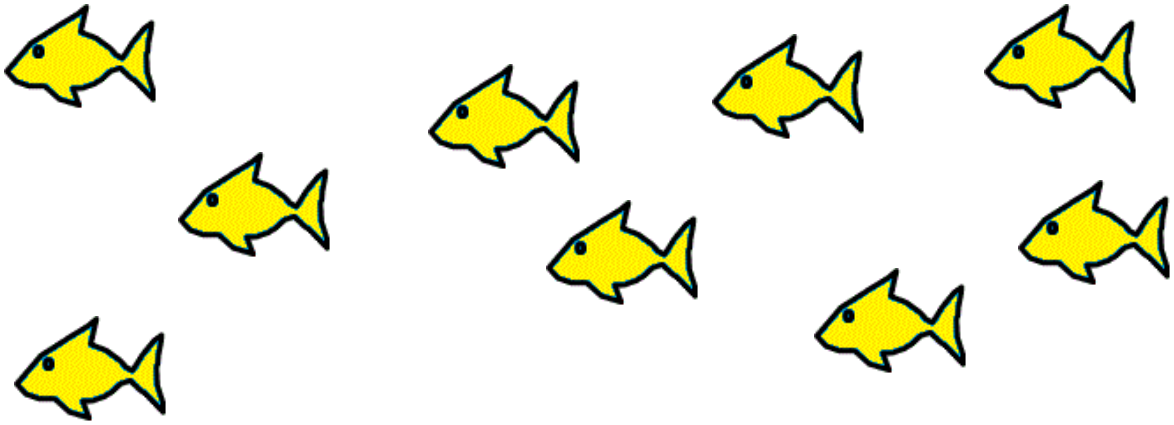

How many fish? 9