Name Date

COUNTING TO 25 SHEET 1

Help Newton to count his apples and pears.

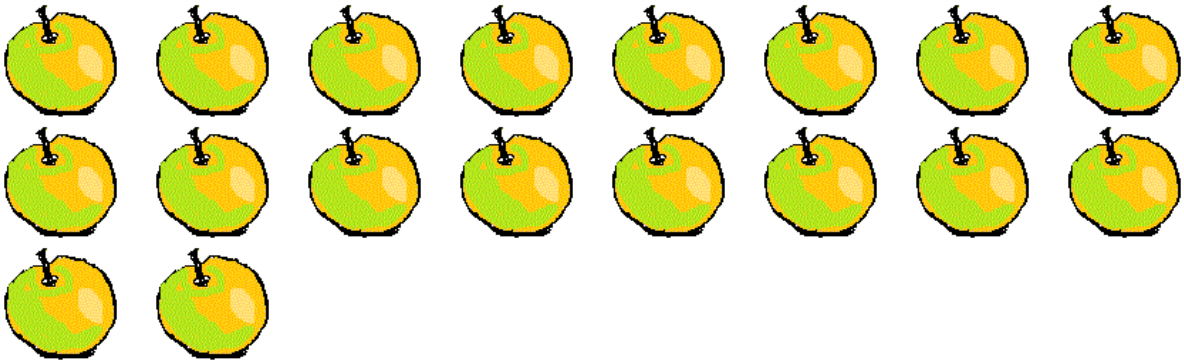

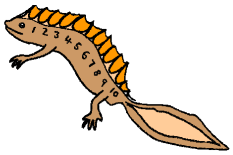

How many apples? _____

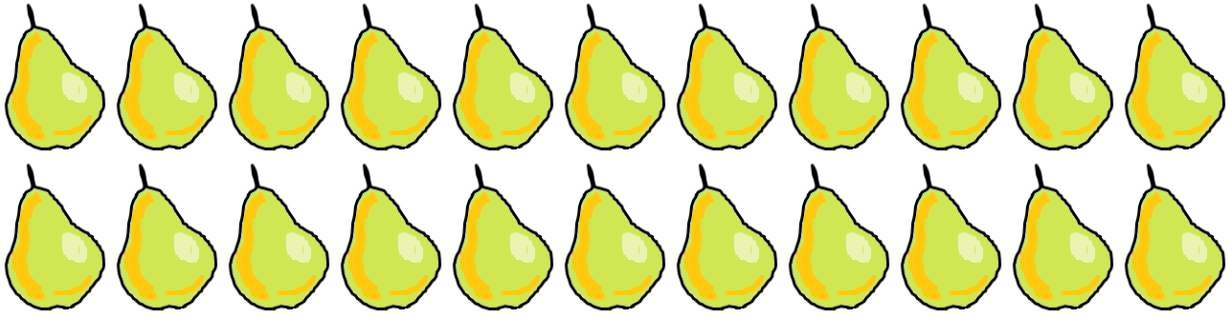

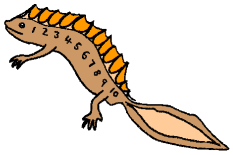

How many pears? _____

Name Date

COUNTING TO 25 SHEET 1 ANSWERS

Help Newton to count his apples and pears.

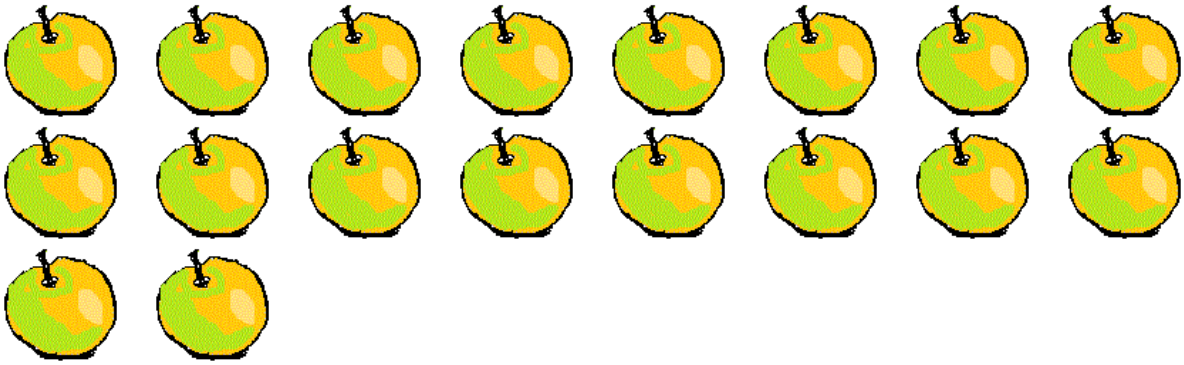

How many apples? 18

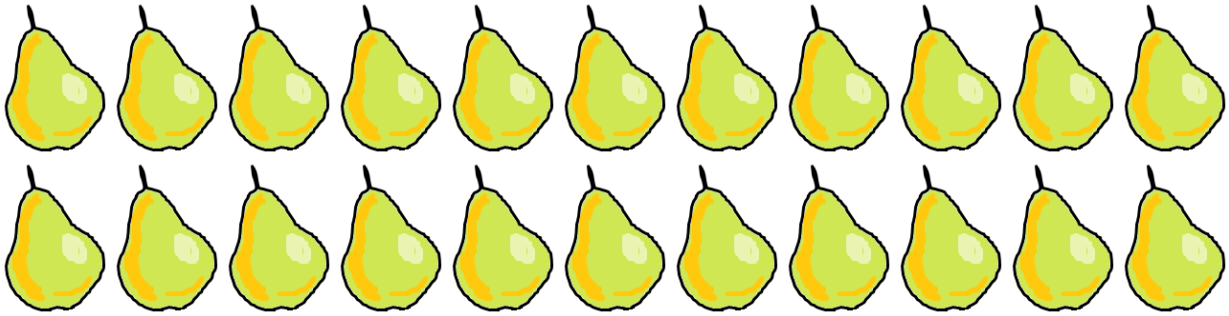

How many pears? 22