Name Date

COUNTING TO 25 SHEET 3

Help Newton to count the frogs and crickets.

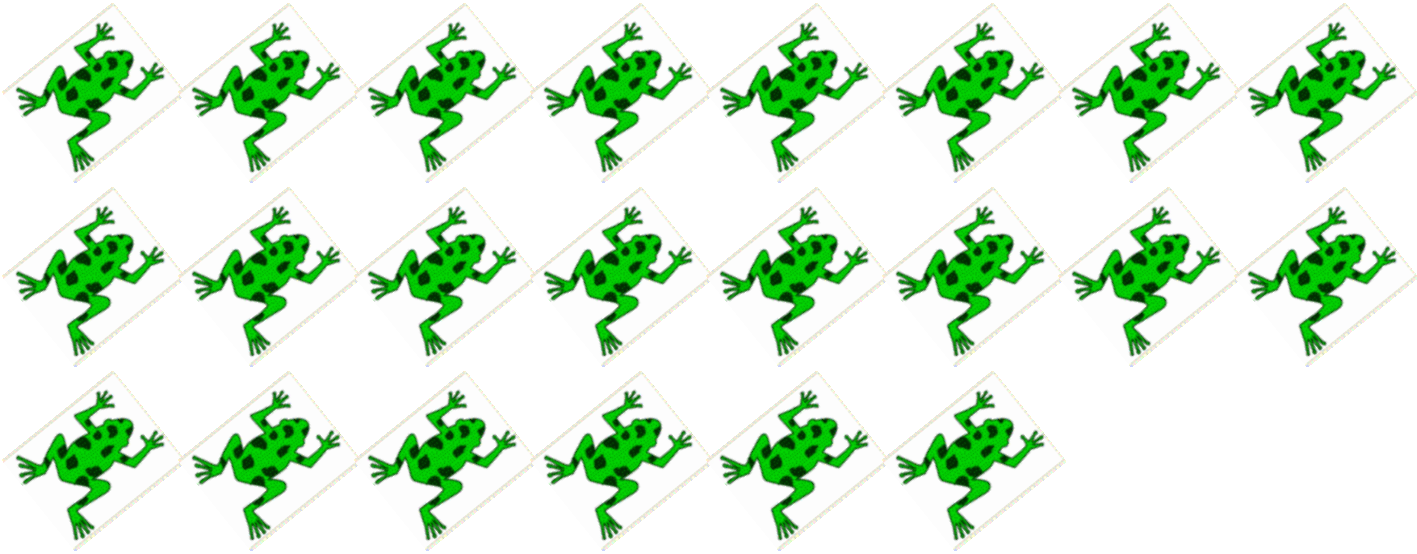

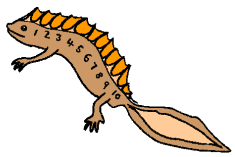

How many frogs? _____

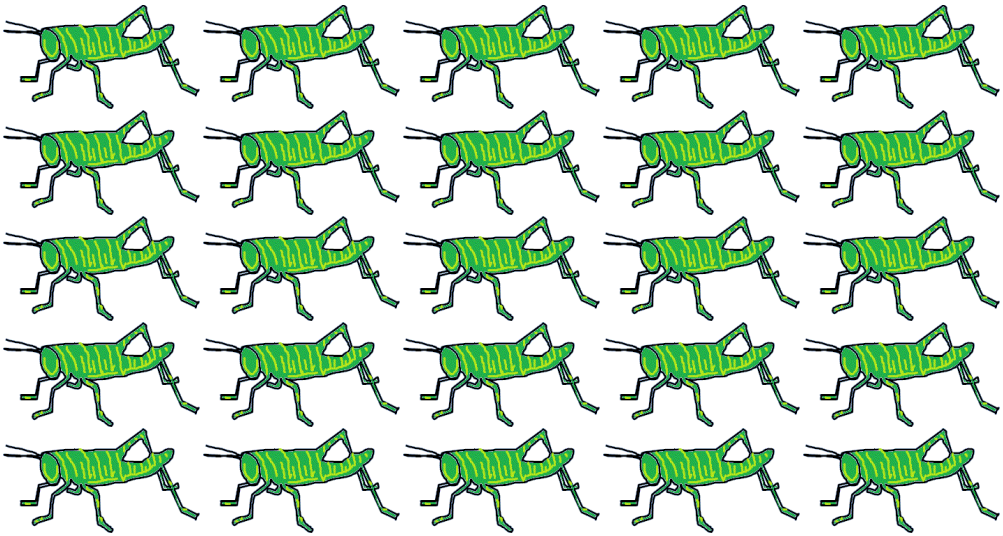

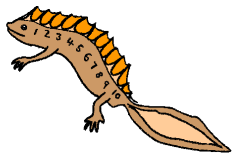

How many crickets? _____

Free Math Sheets, Math Games and Math Help
MATH-SALAMANDERS.COM

Name Date

COUNTING TO 25 SHEET 3 ANSWERS

Help Newton to count the frogs and crickets.

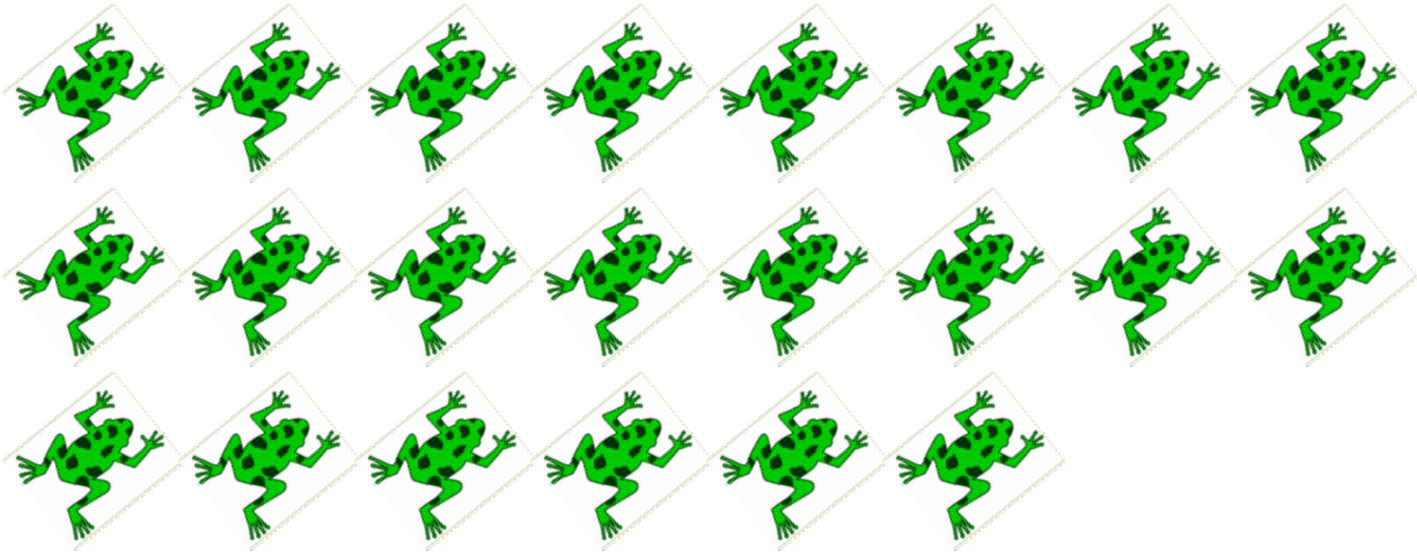

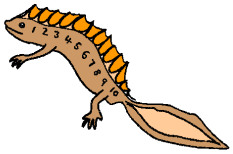

How many frogs? 22

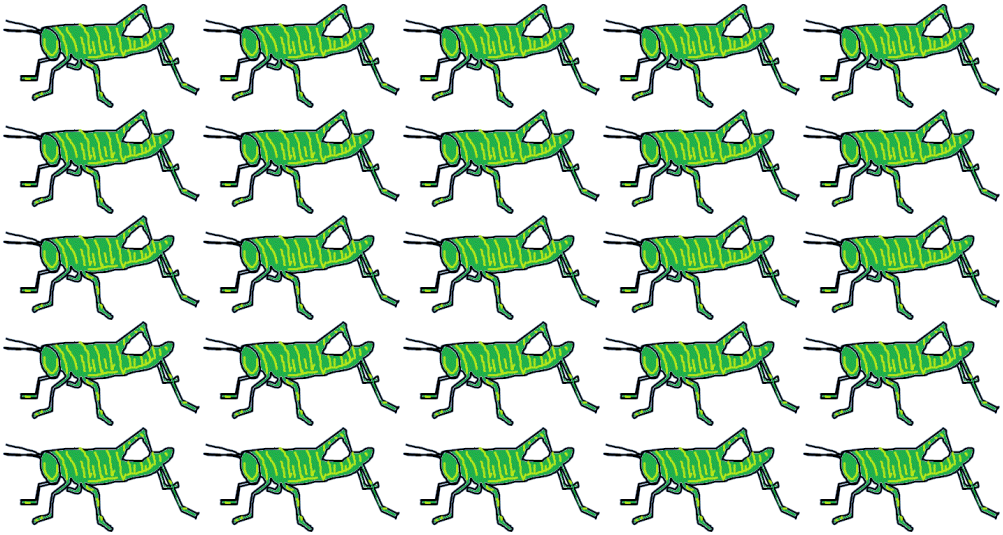

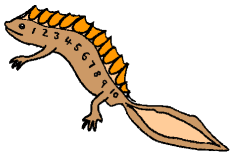

How many crickets? 25

Free Math Sheets, Math Games and Math Help
MATH-SALAMANDERS.COM