Name Date

COUNTING TO 25 SHEET 5

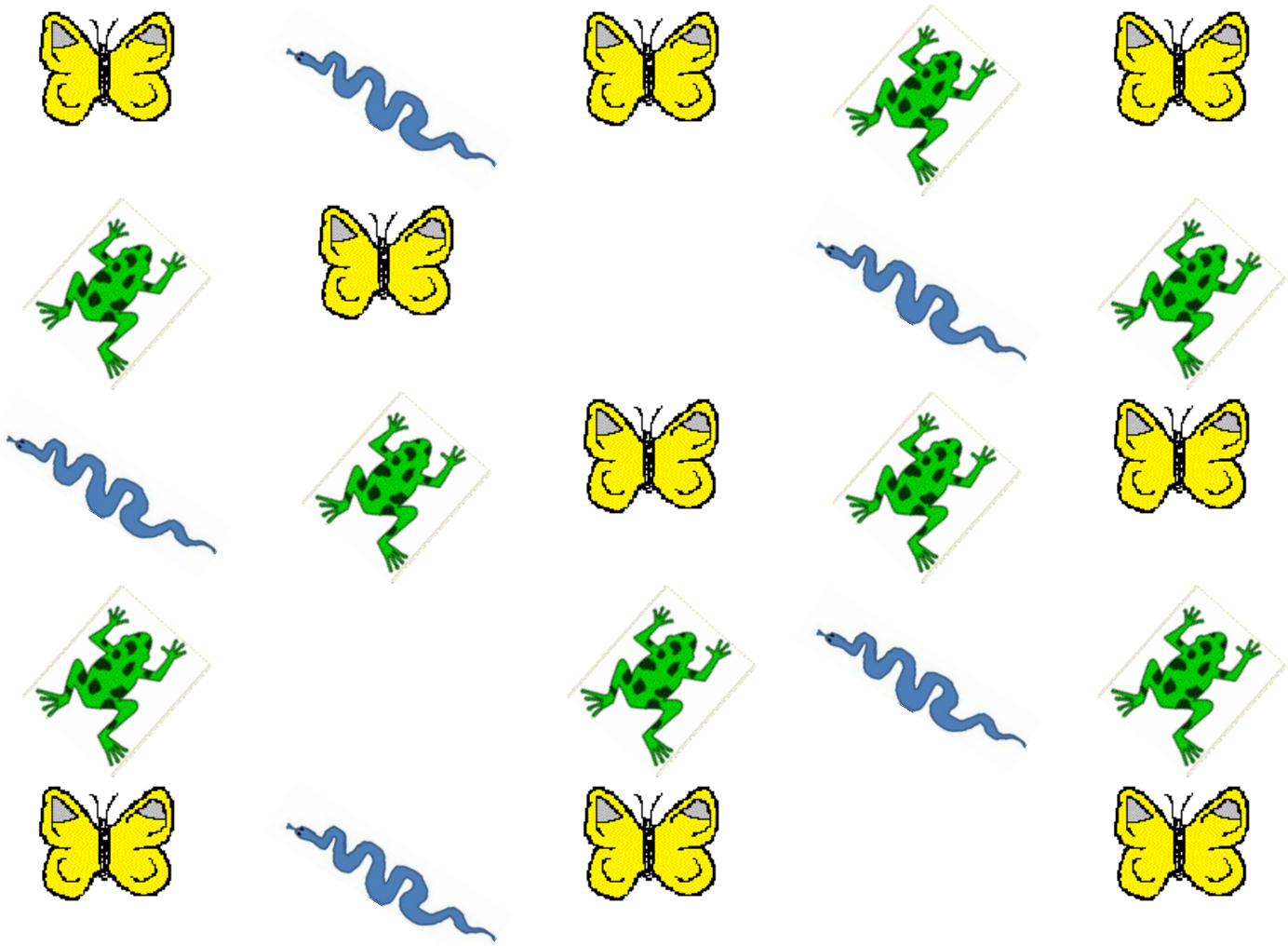

Help Newton to count the creatures.

How many snakes? _____

How many frogs? _____

How many butterflies? _____

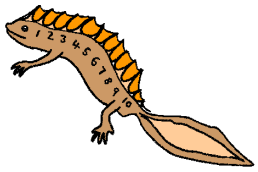

How many altogether? _____

Free Math Sheets, Math Games and Math Help
MATH-SALAMANDERS.COM

Name Date

COUNTING TO 25 SHEET 5 ANSWERS

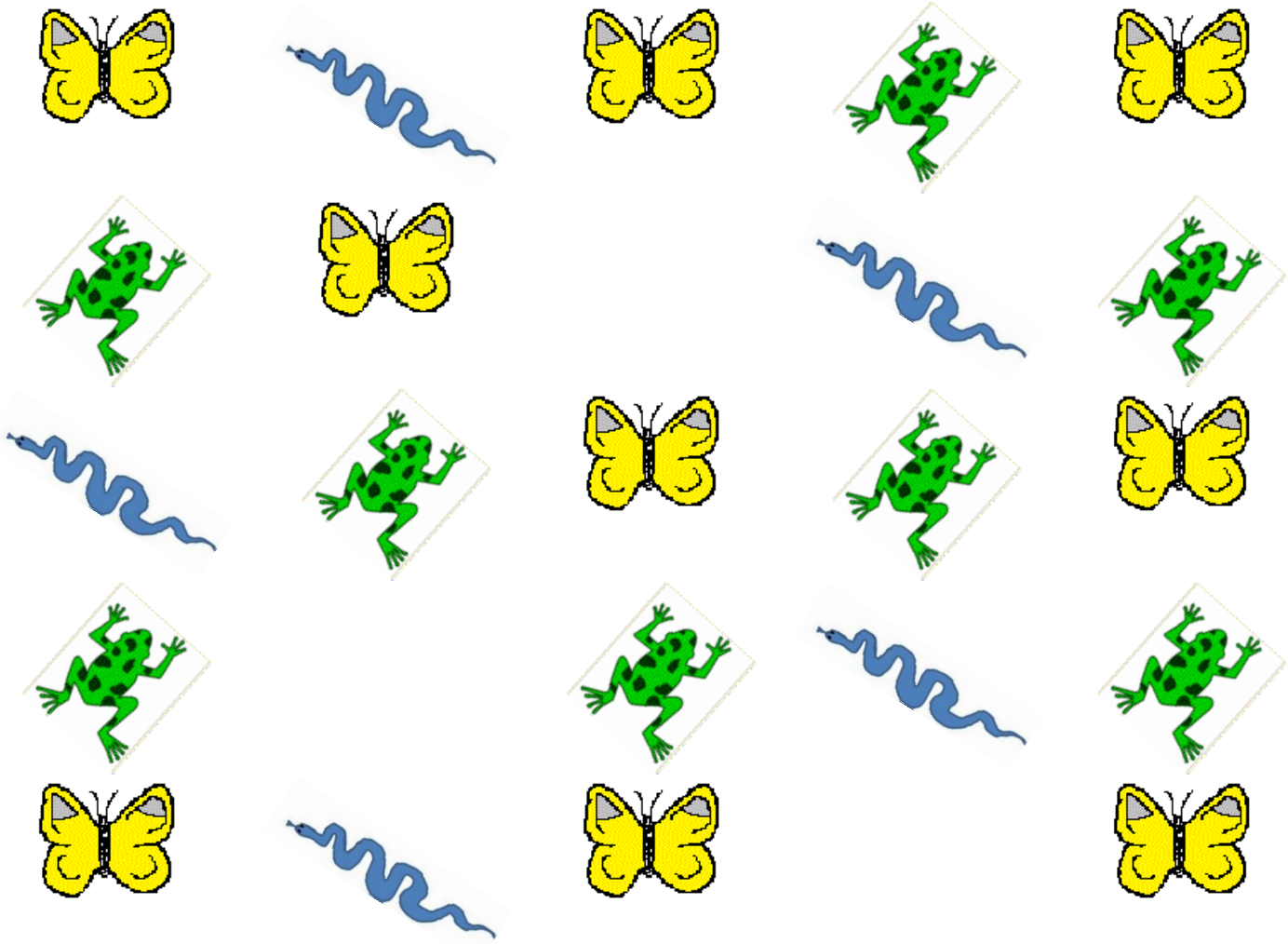

Help Newton to count the creatures.

How many snakes? 5

How many frogs? 8

How many butterflies? 9

How many altogether? 22

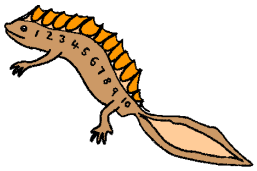

Free Math Sheets, Math Games and Math Help
MATH-SALAMANDERS.COM