Name Date

COUNTING TO 25 SHEET 6

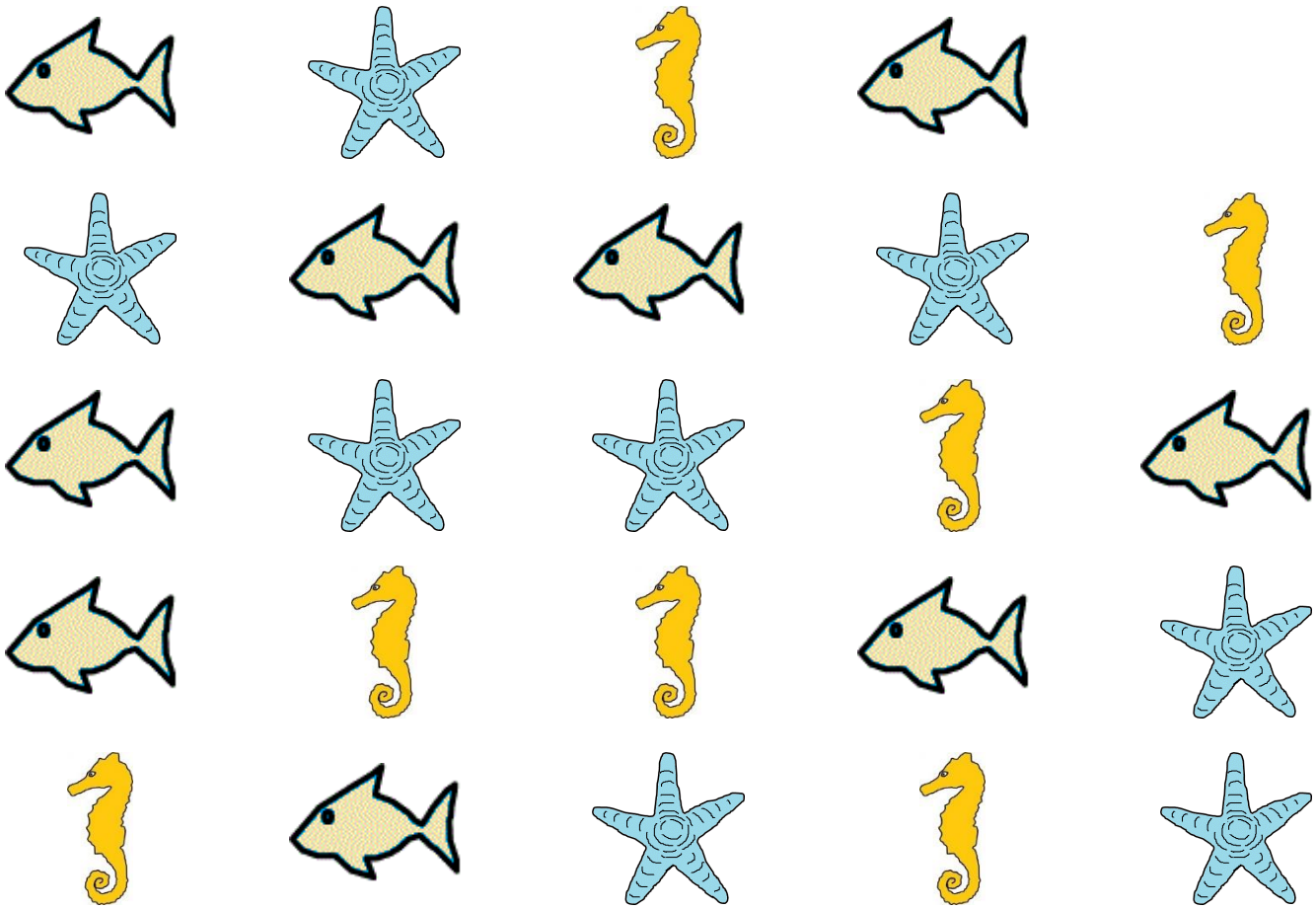

Help Newton to count the creatures.

How many fish? _____ 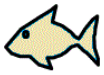

How many seahorses? _____ 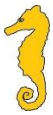

How many starfish? _____ 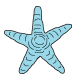

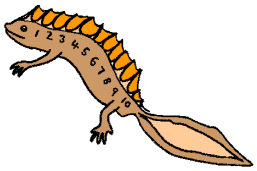

How many altogether? _____

Free Math Sheets, Math Games and Math Help
MATH-SALAMANDERS.COM

Name Date

COUNTING TO 25 SHEET 6 ANSWERS

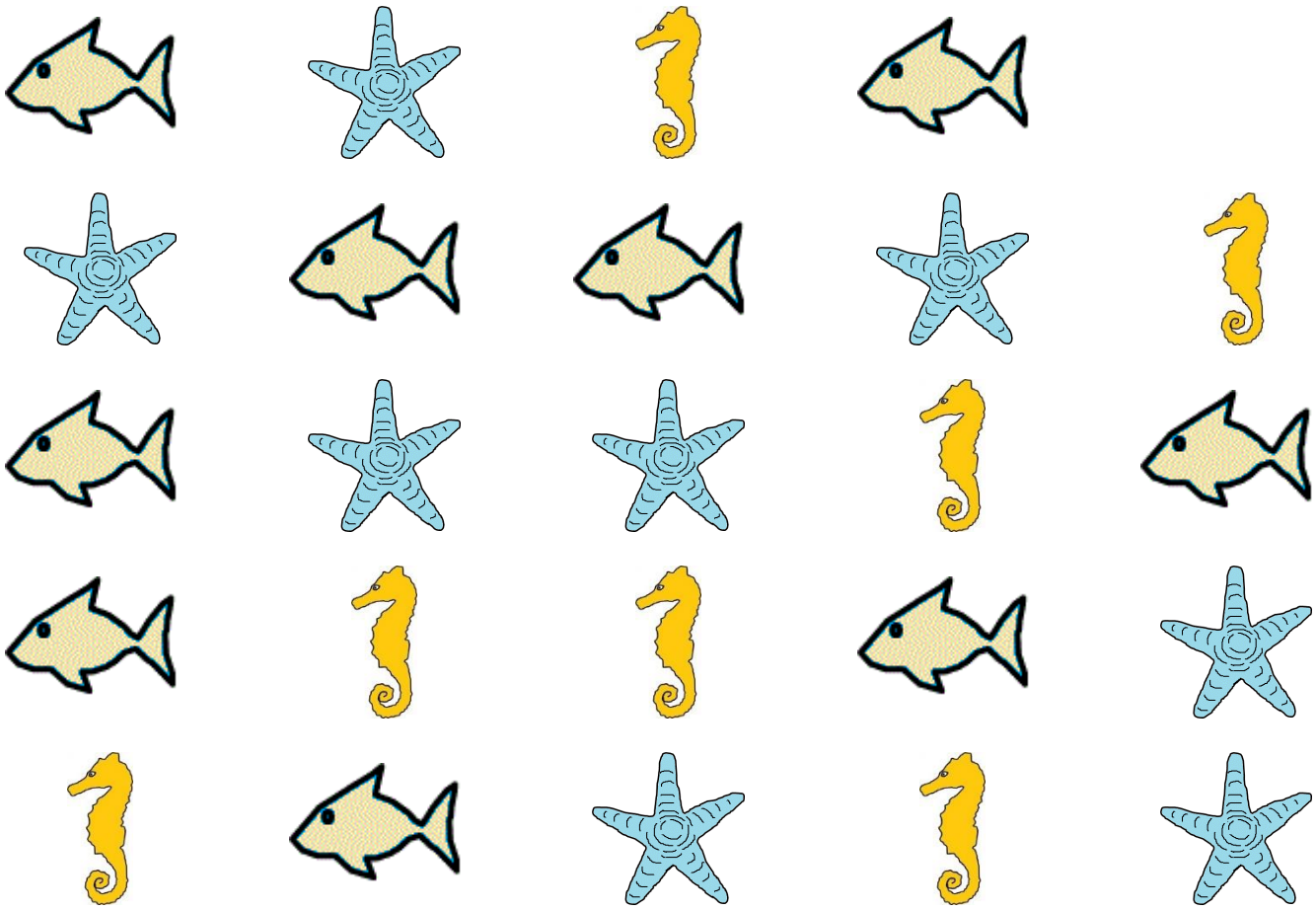

Help Newton to count the creatures.

How many fish? 9 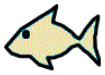

How many seahorses? 7 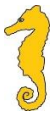

How many starfish? 8 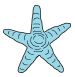

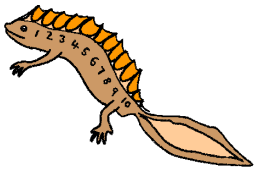

How many altogether? 24

Free Math Sheets, Math Games and Math Help
MATH-SALAMANDERS.COM