Name Date

COUNTING TO 5 SHEET 2

Count the spots on Newton the Number Newt.

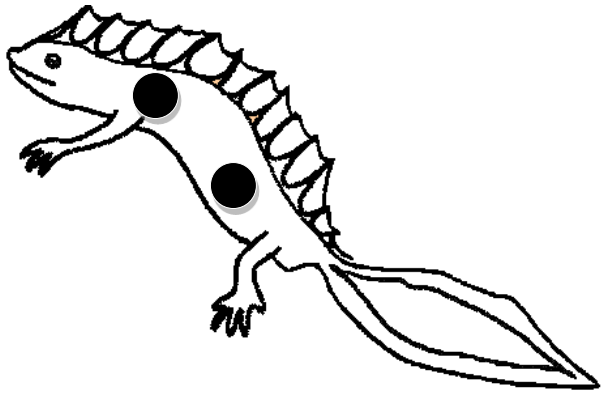

How many spots? ____

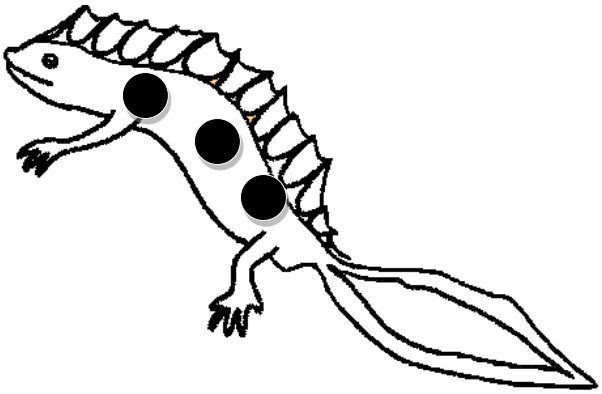

How many spots? ____

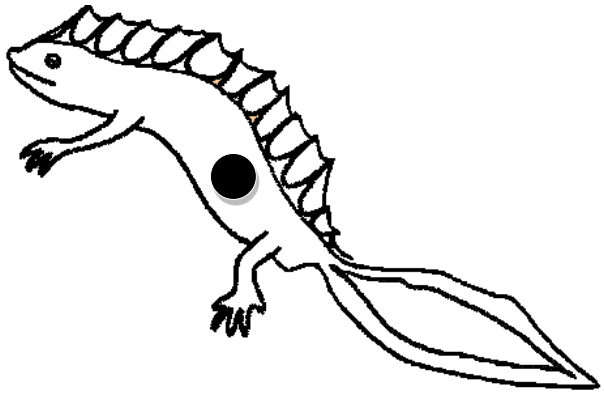

How many spots? ____

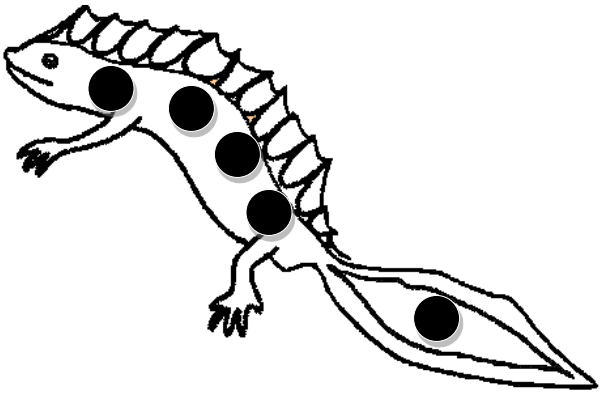

How many spots? ____

Name Date

COUNTING TO 5 SHEET 2 ANSWERS

Count the spots on Newton the Number Newt.

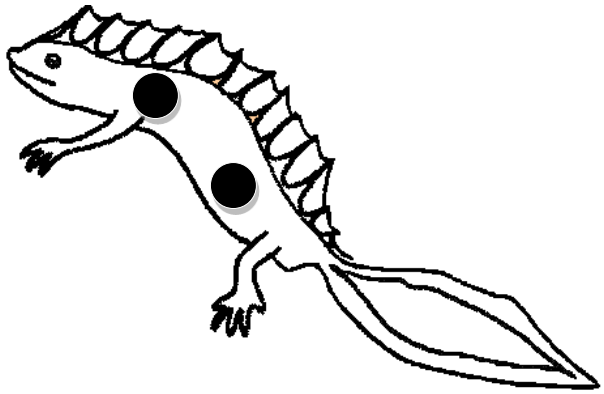

How many spots? 2

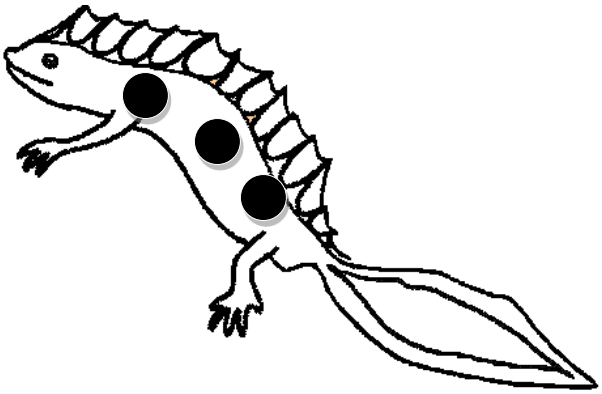

How many spots? 3

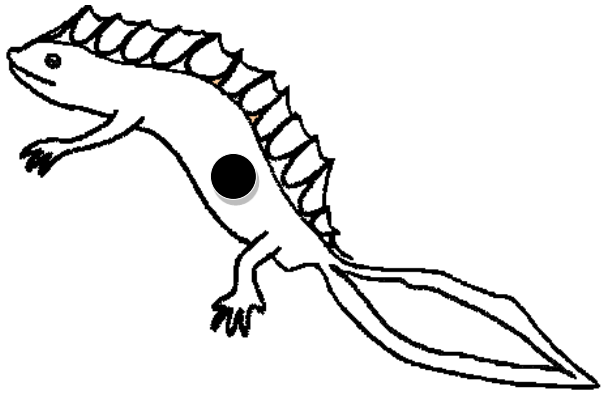

How many spots? 1

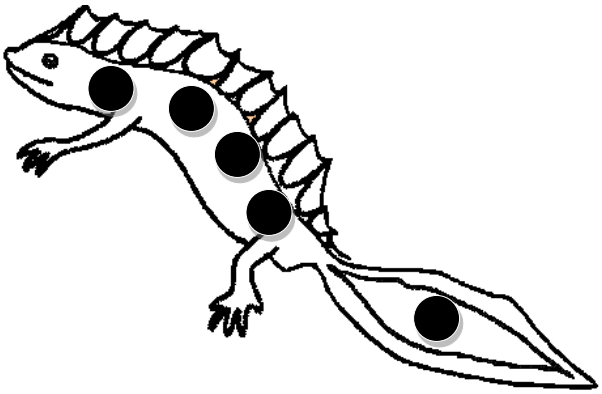

How many spots? 5