Name Date

COUNTING TO 5 SHEET 6

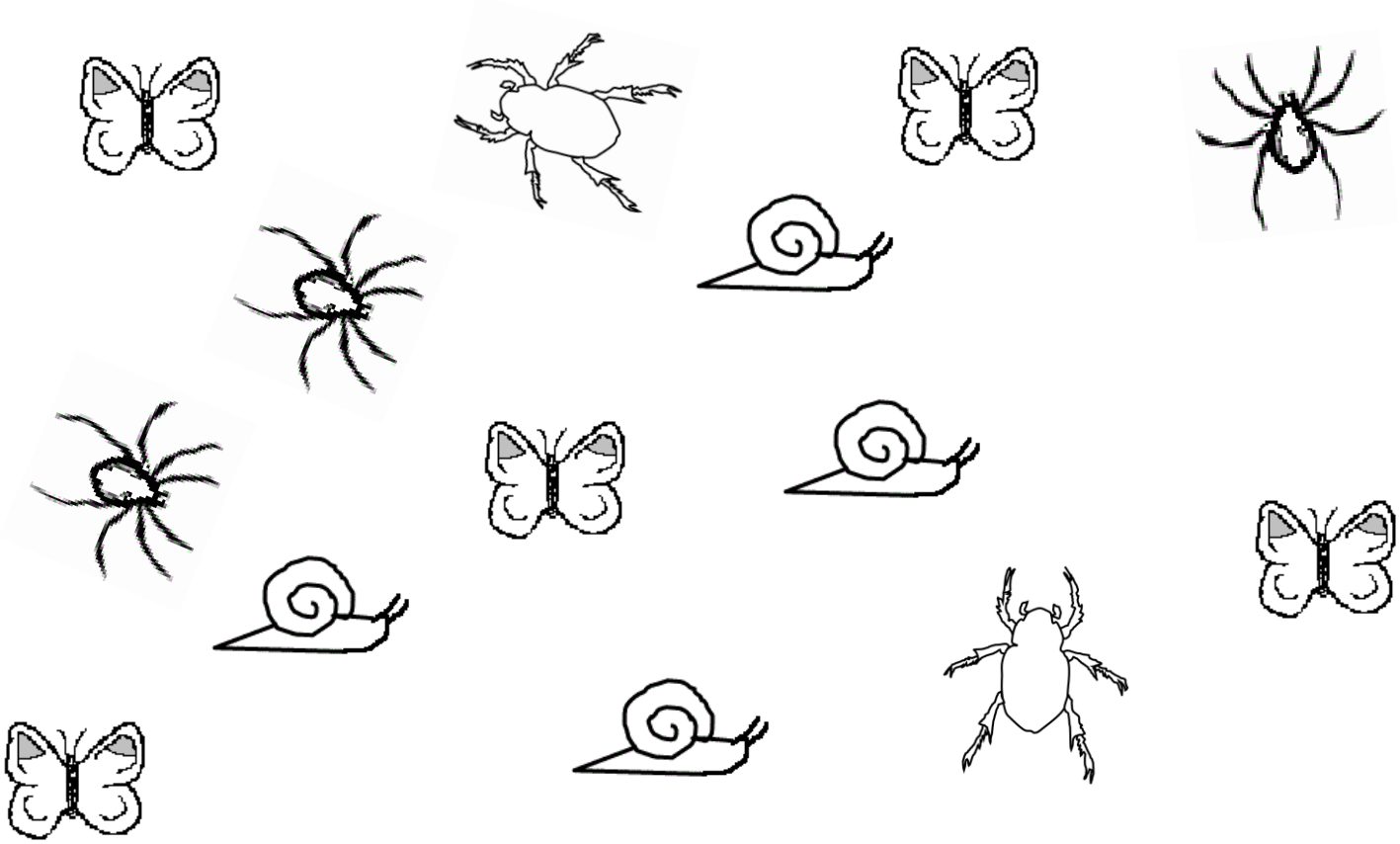

Help Newton to count the creatures.

How many spiders? _____ 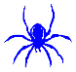

How many snails? _____ 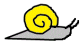

How many butterflies? _____ 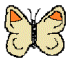

How many beetles? _____ 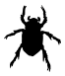

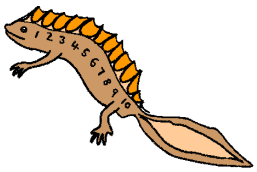

Free Math sheets, Math games and Math help
MATH-SALAMANDERS.COM

Name Date

COUNTING TO 5 SHEET 6 ANSWERS

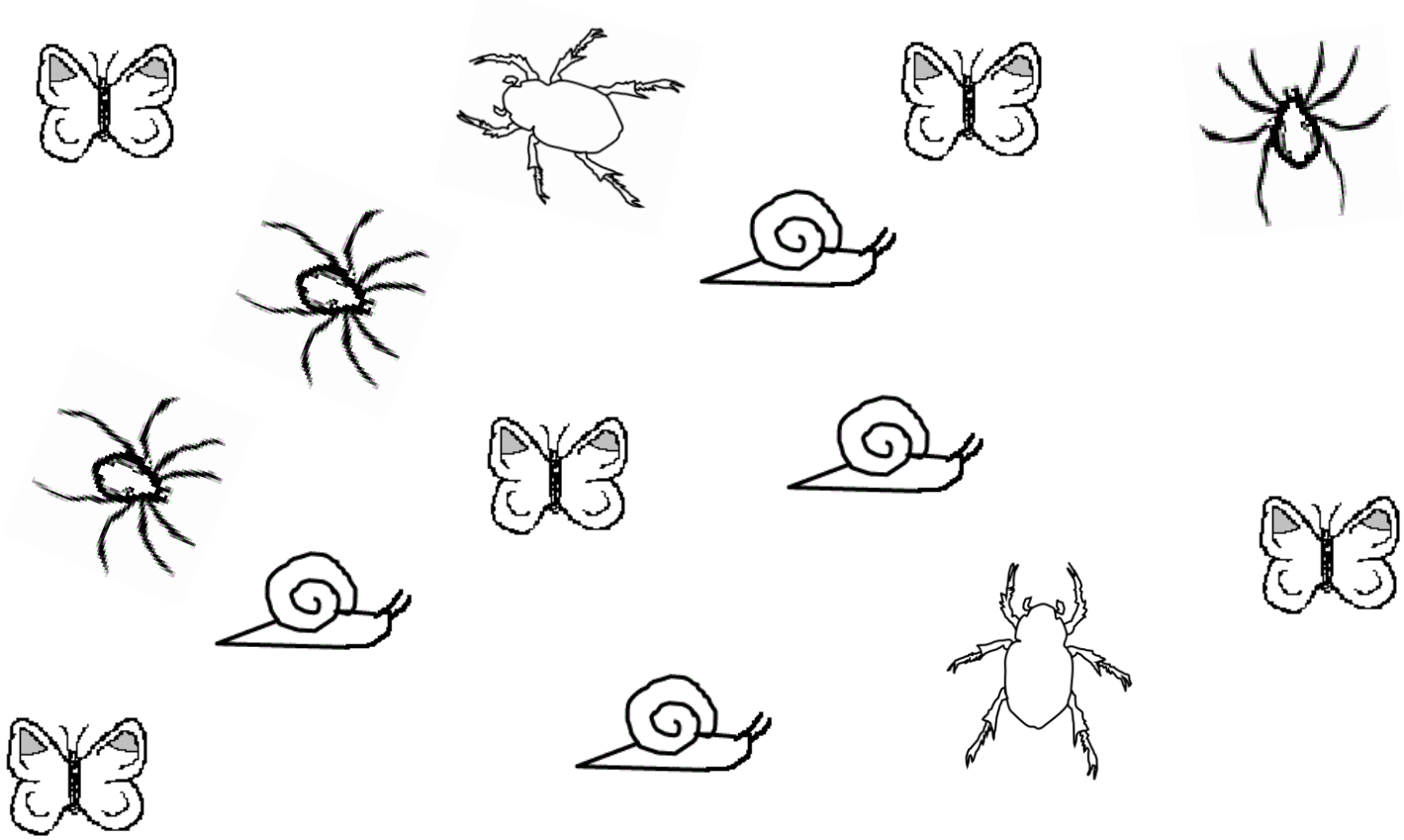

Help Newton to count the creatures.

How many spiders? 3

How many snails? 4

How many butterflies? 5

How many beetles? 2

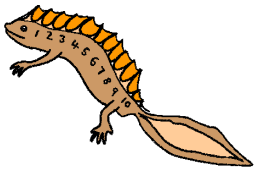