Name Date

CAPTAIN'S SQUARE PUZZLE 3

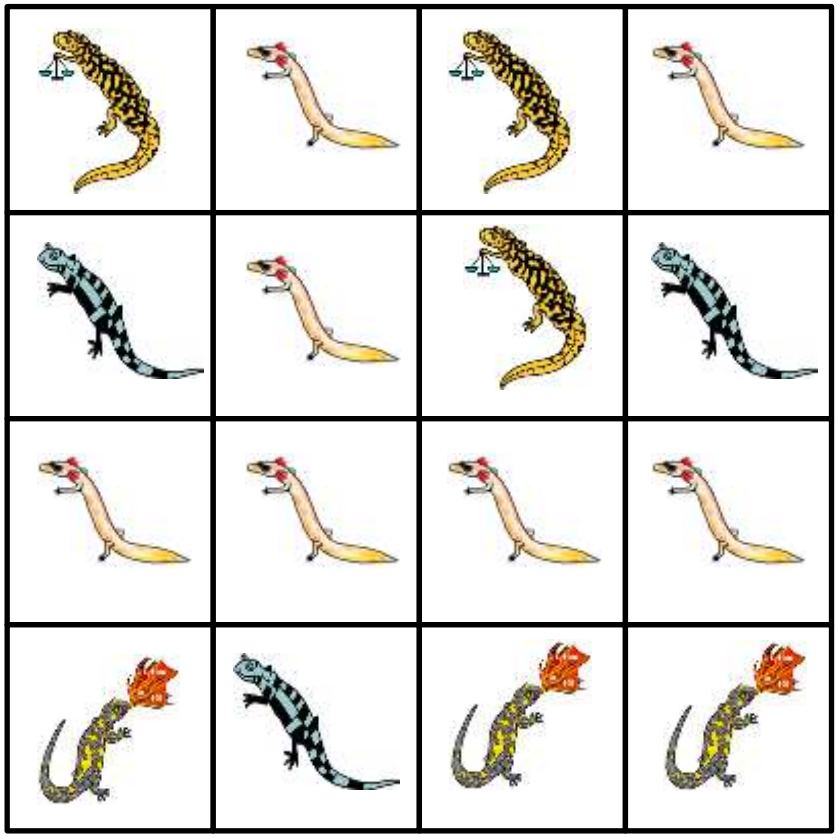

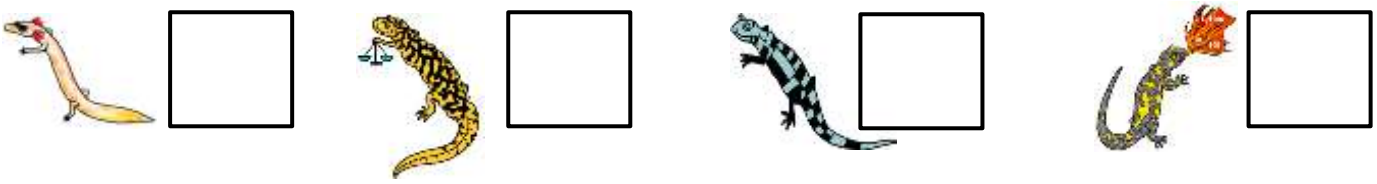

Each salamander is worth a different value between 1 and 5.

The total of each horizontal line of salamanders is worked out for you.

= 10

= 13

= 12

= 19

How much is each salamander worth?

Free Math Sheets, Math Games and Math Help
MATH-SALAMANDERS.COM

Name Date

CAPTAIN'S SQUARE PUZZLE 3 ANSWERS

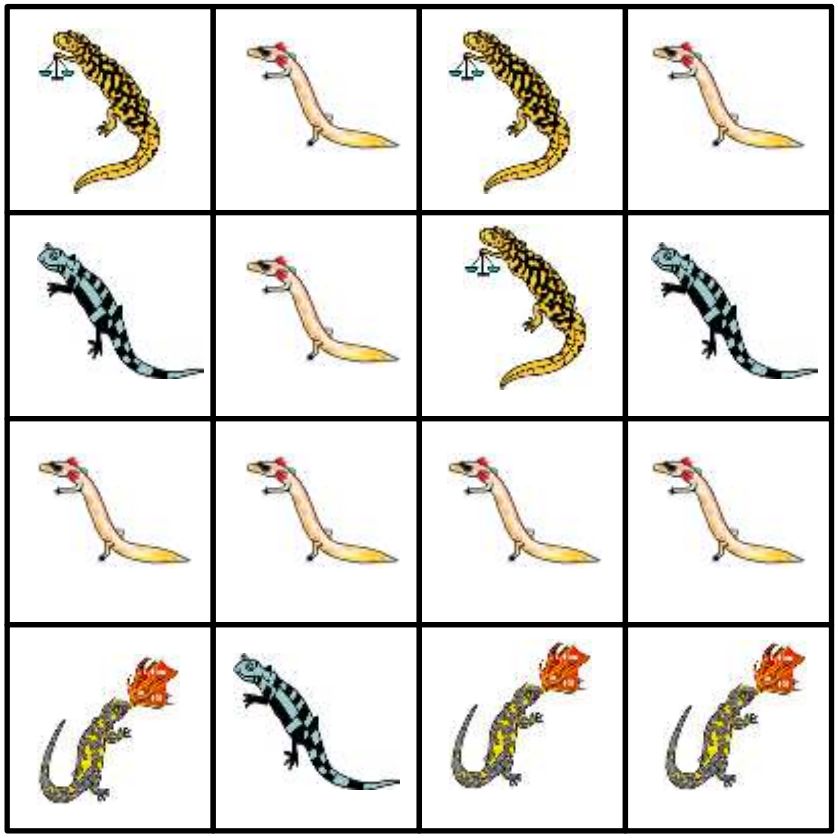

Each salamander is worth a different value between 1 and 5.

The total of each horizontal line of salamanders is worked out for you.

= 10

= 13

= 12

= 19

How much is each salamander worth?

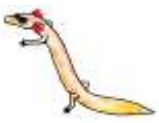 3

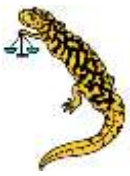 2

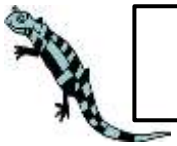 4

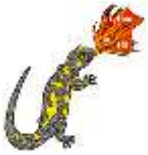 5

Free Math Sheets, Math Games and Math Help
MATH-SALAMANDERS.COM