Name Date

CAPTAIN'S SQUARE PUZZLE 4

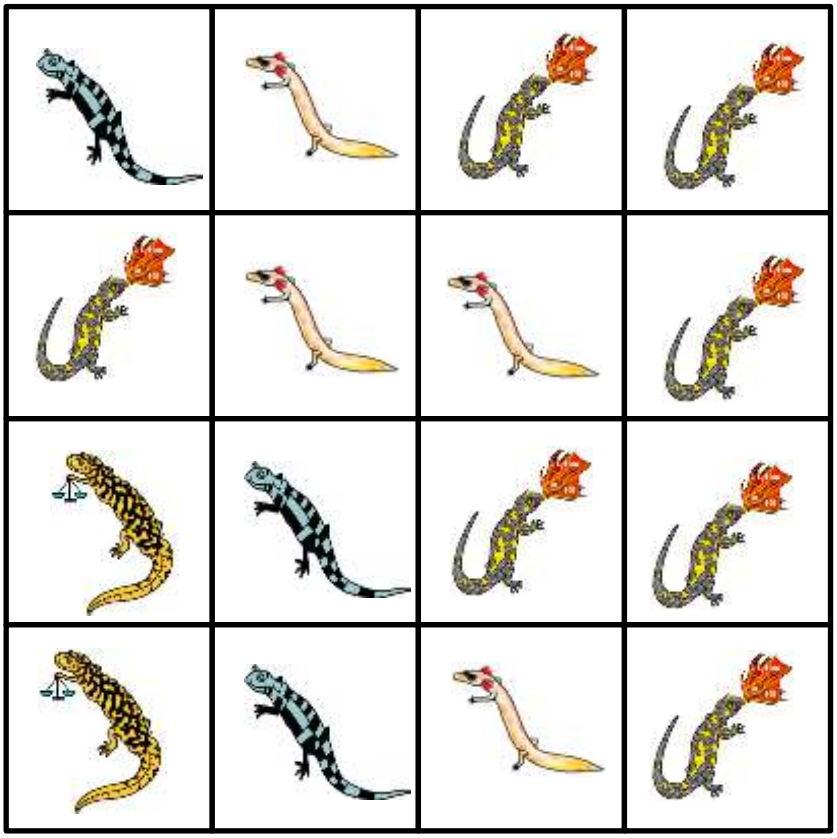

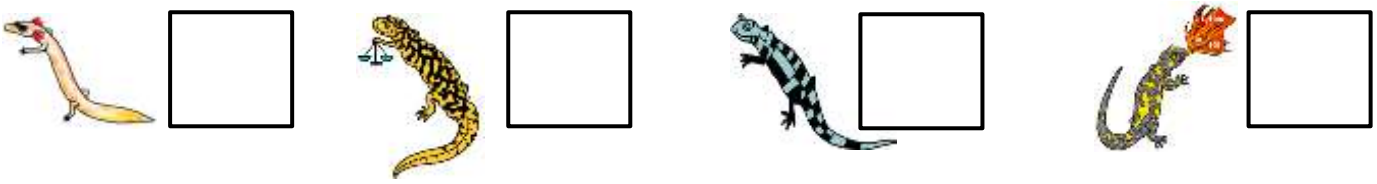

Each salamander is worth a different value between 1 and 10.

The total of each vertical line of salamanders is worked out for you.

= 24 = 26 = 30 = 24

How much is each salamander worth?

Name Date

CAPTAIN'S SQUARE PUZZLE 4 ANSWERS

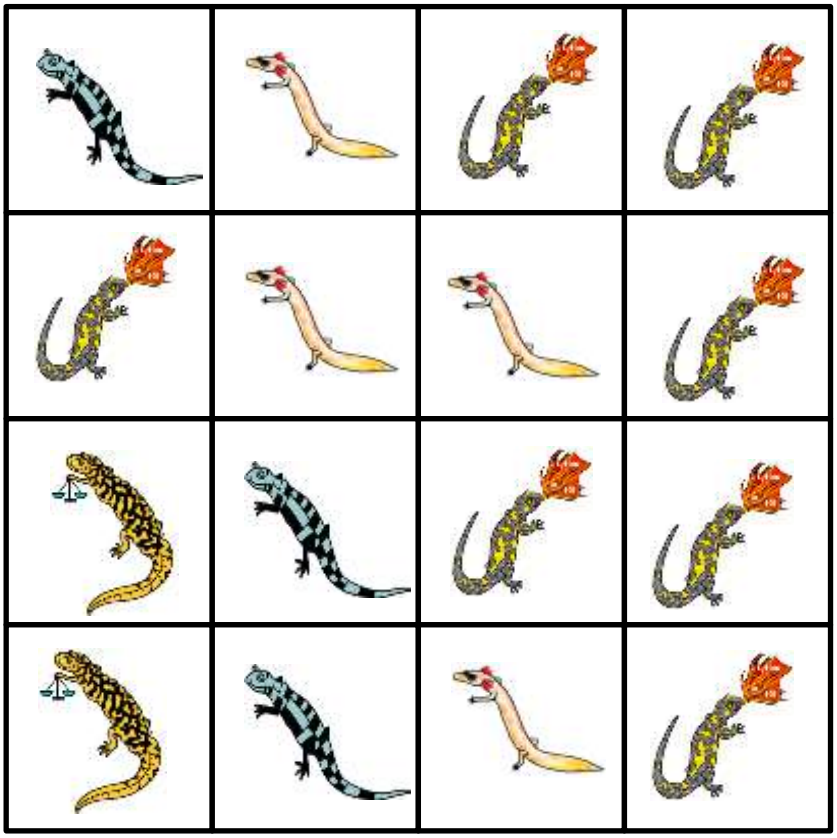

Each salamander is worth a different value between 1 and 10.

The total of each vertical line of salamanders is worked out for you.

= 24 = 26 = 30 = 24

How much is each salamander worth?

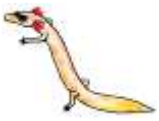 9

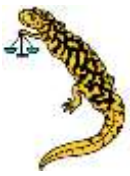 7

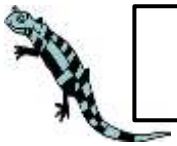 4

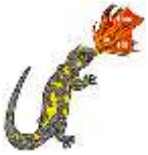 6

Free Math Sheets, Math Games and Math Help
MATH-SALAMANDERS.COM