Name Date

IDENTIFY SIMPLE 3D SHAPES 2

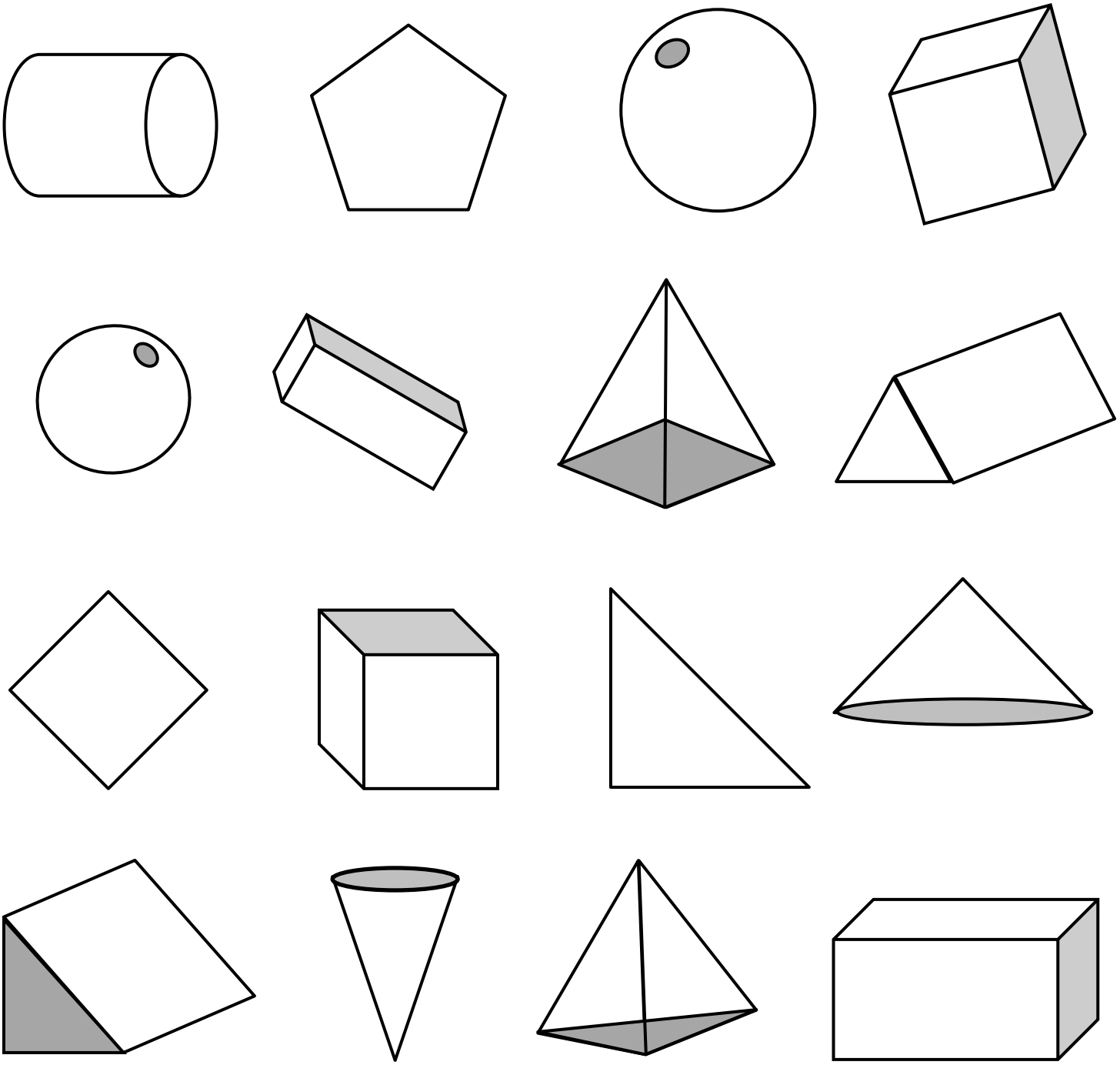

Shade in the 3D shapes as follows:

Cubes	Cuboids	Cones	Spheres	Pyramids

Free Math sheets, Math games and Math help
MATH-SALAMANDERS.COM

Name Date

IDENTIFY SIMPLE 3D SHAPES 2 ANSWERS

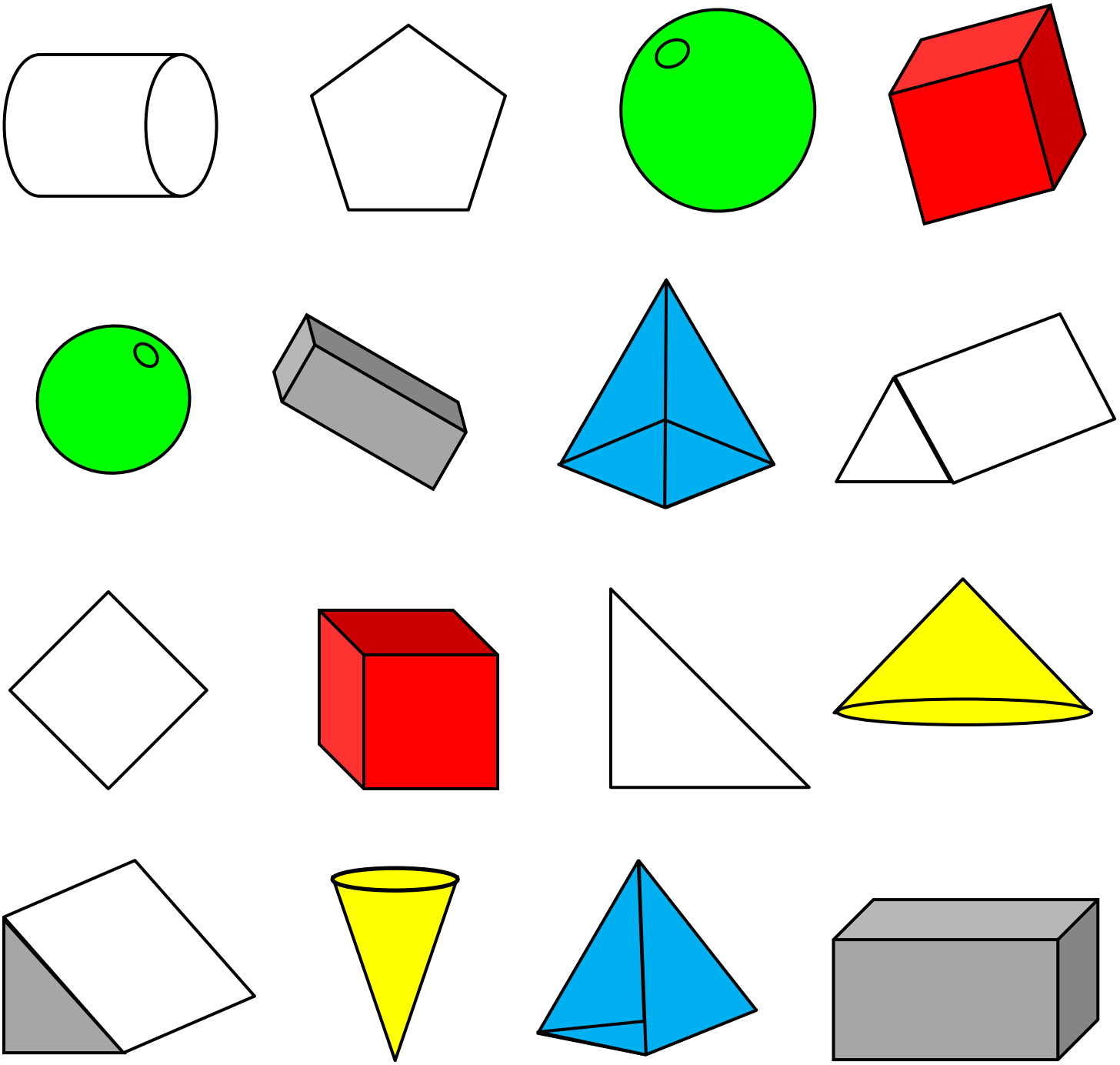

Shade in the 3D shapes as follows:

Cubes	Cuboids	Cones	Spheres	Pyramids

Free Math sheets, Math games and Math help
MATH-SALAMANDERS.COM