Name Date

IDENTIFY 3D SHAPES SHEET 1

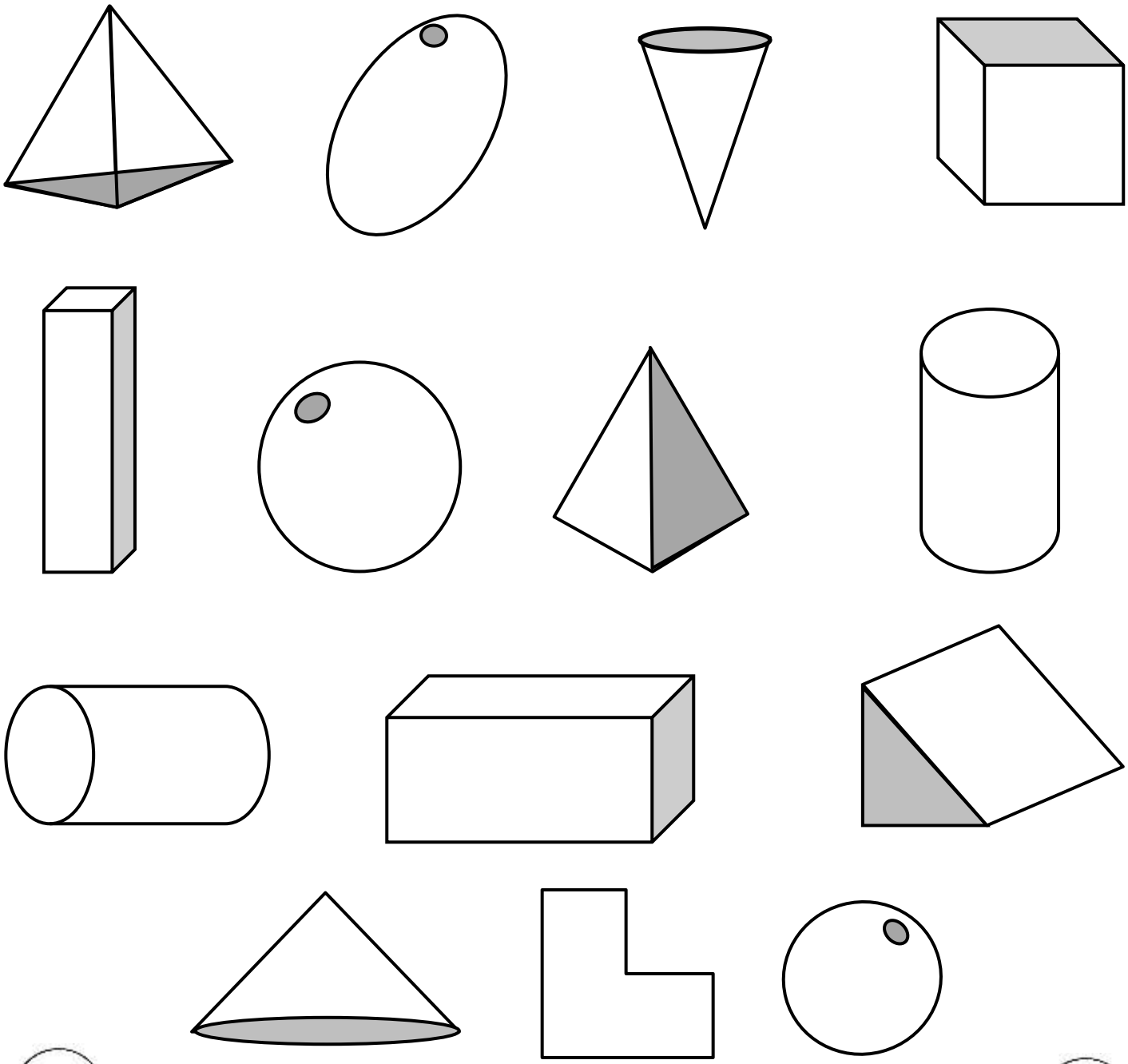

Shade in the 3d shapes as follows:

Prisms – yellow	*Spheres – blue*	*Cones – red*	*Pyramids - green*

Remember - cubes and cuboids are types of prisms!

Free Math Sheets, Math Games and Math Help
MATH-SALAMANDERS.COM

Name Date

IDENTIFY 3D SHAPES SHEET 1 ANSWERS

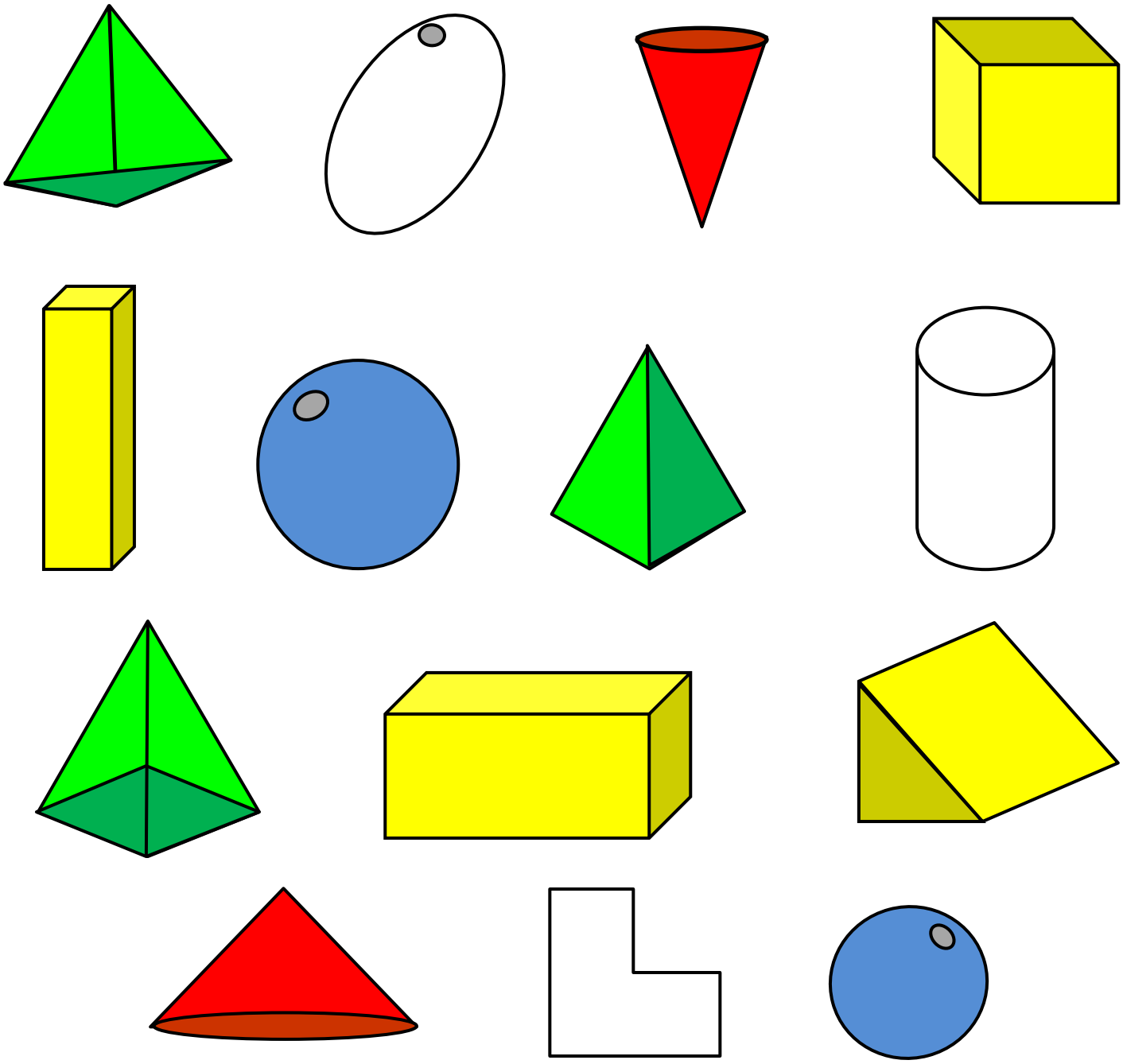

Shade in the 3d shapes as follows:

Prisms – yellow	*Spheres – blue*	*Cones – red*	*Pyramids - green*

Remember - cubes and cuboids are types of prisms!