Name Date

WHICH SHAPES TESSELLATE? SHEET 1

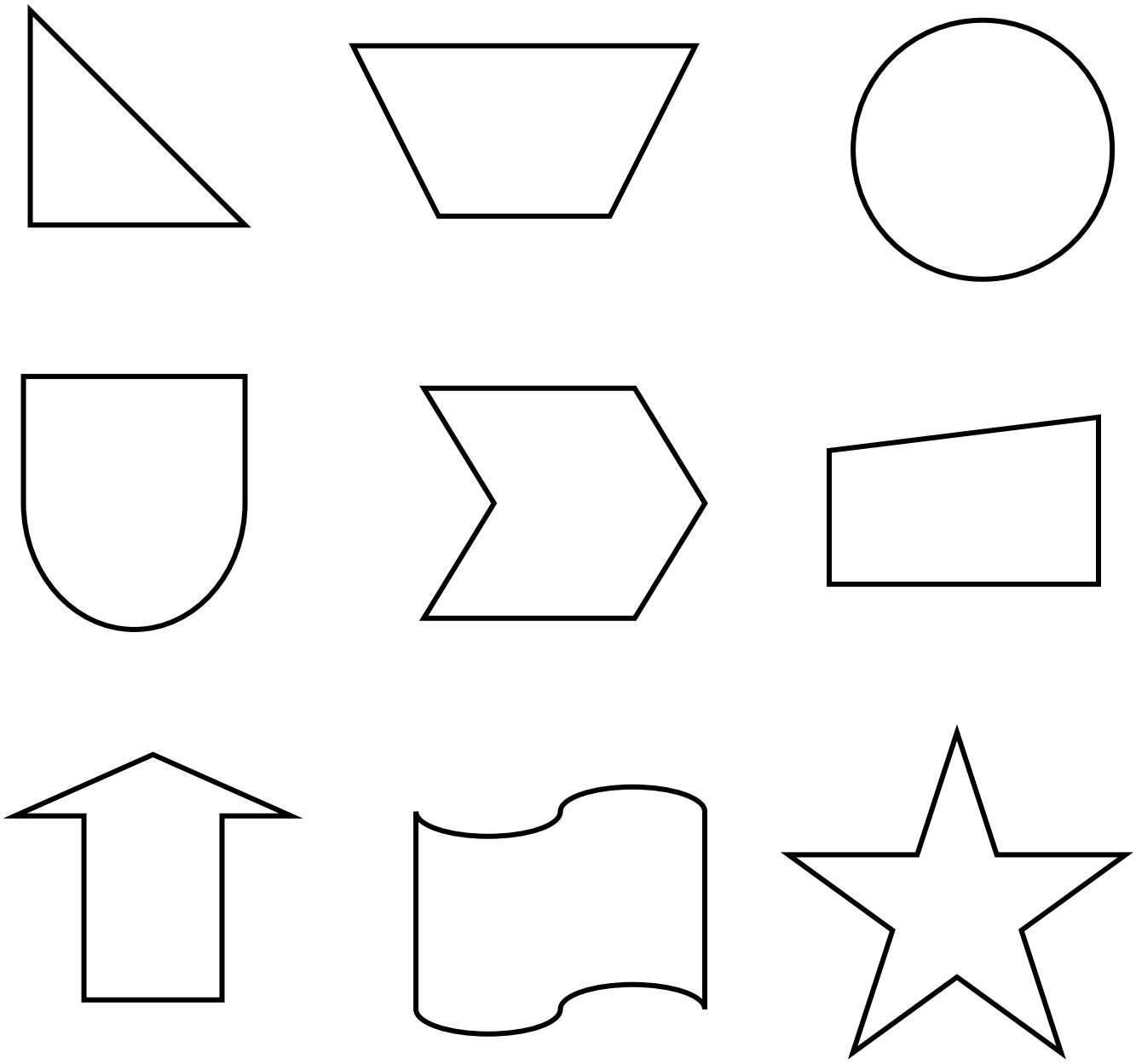

Which of these 2d shapes tessellate?

Remember you can only use the shape on its own for each pattern.

Name Date

WHICH SHAPES TESSELLATE? SHEET 1 ANSWERS

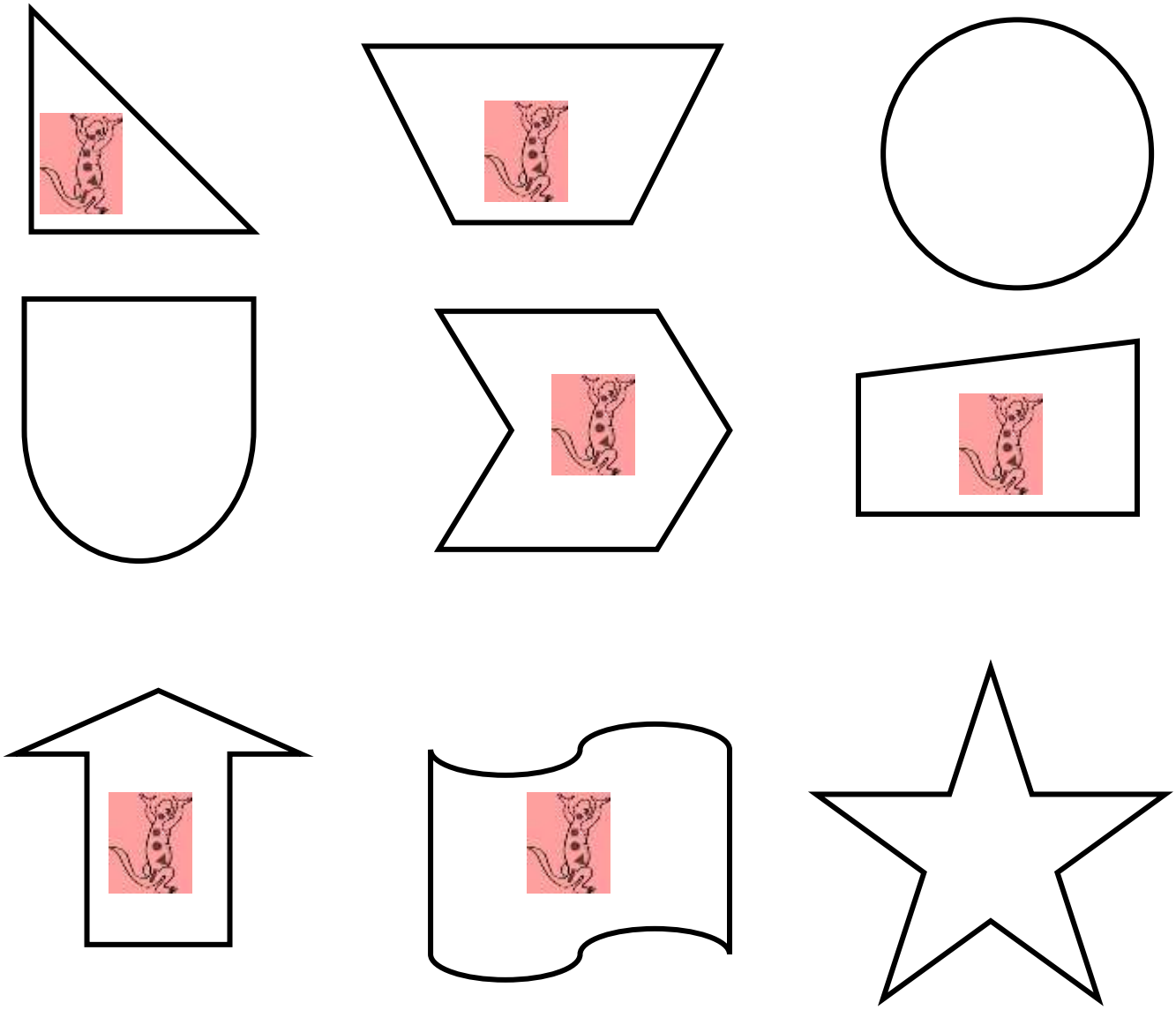

The shapes with the salamanders in will tessellate.