Name Date

PERIMETER OF RIGHT TRIANGLE 1

Find the perimeter of these right triangles by measuring the sides with a ruler.
Give your answers in cm to 1dp.

1) 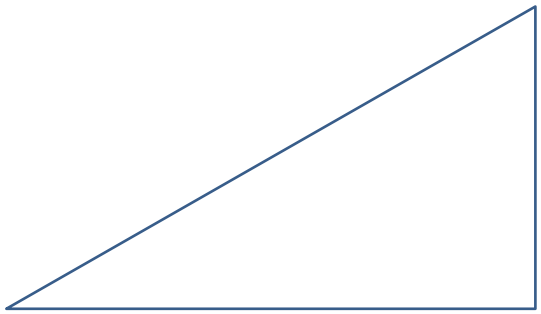	2) 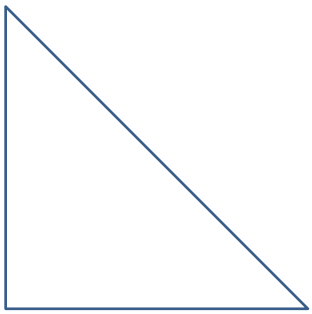
Perimeter:	Perimeter:
3) 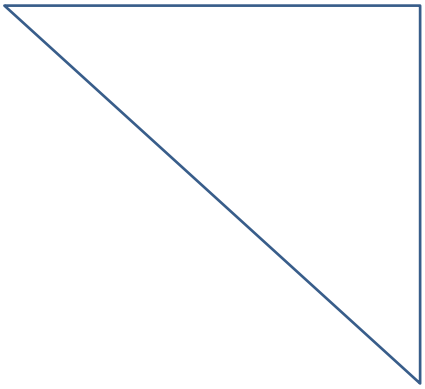	4) 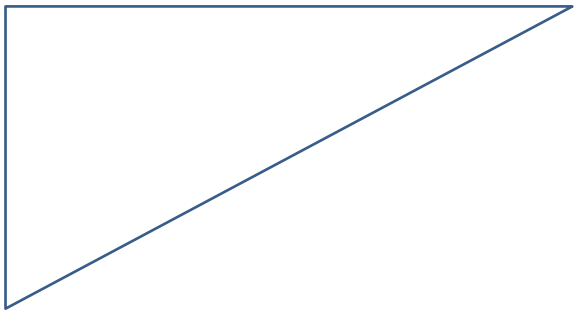
Perimeter:	Perimeter:
5) 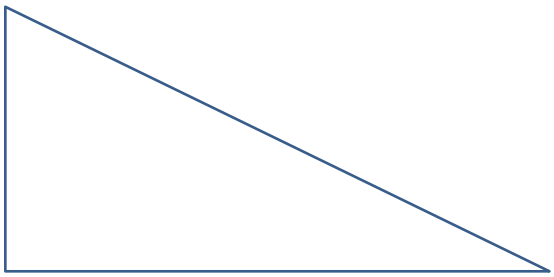	6) 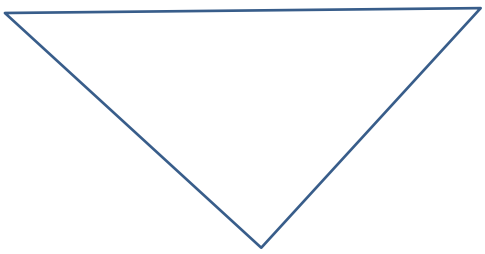
Perimeter:	Perimeter: