Name Date

# CHRISTMAS SQUARE ADDING PUZZLE 1

Each picture below has a value shown in the boxes below.

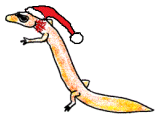 2 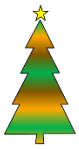 3 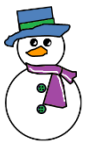 1 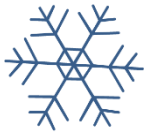 4

Work out the total of each horizontal and vertical line of the puzzle.

| | | | |
|---|---|---|---|
| 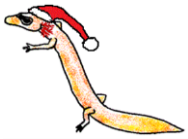 | 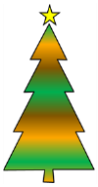 | 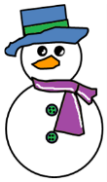 | = 6 |
| 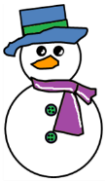 | 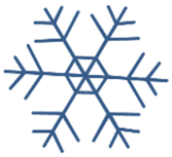 | 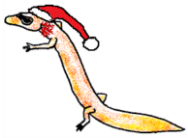 | = ____ |
| 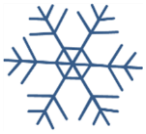 | 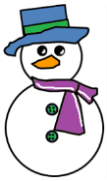 | 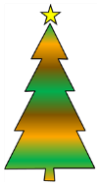 | = ____ |
| = ____ | = ____ | = ____ | |

Name Date

# CHRISTMAS SQUARE ADDING PUZZLE 1 ANSWERS

Each picture below has a value shown in the boxes below.

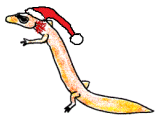 2 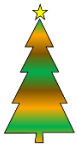 3 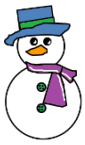 1 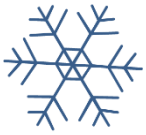 4

Work out the total of each horizontal and vertical line of the puzzle.

| | | | |
|---|---|---|---|
| 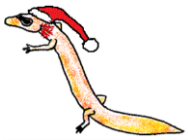 | 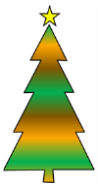 | 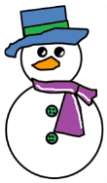 | = 6 |
| 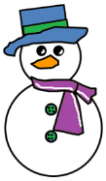 | 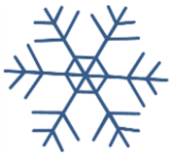 | 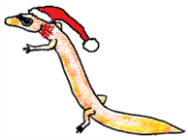 | = 7 |
| 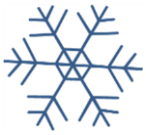 | 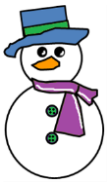 | 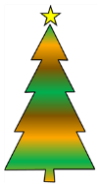 | = 8 |
| = 7 | = 8 | = 6 | |