Name Date

CHRISTMAS SQUARE ADDING PUZZLE 5

Each picture below has a value shown in the boxes below.

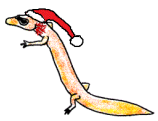 50

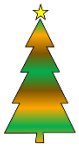 20

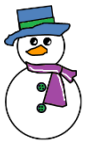 40

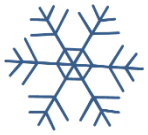 30

Work out the total of each horizontal and vertical line of the puzzle.

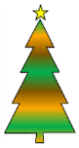	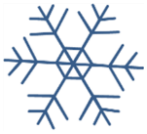	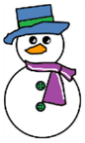	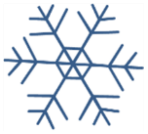	= 120
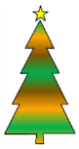	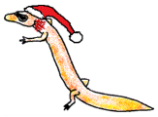	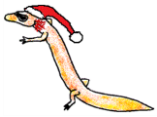	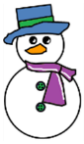	= _____
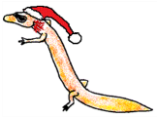	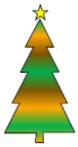	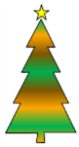	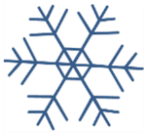	= _____
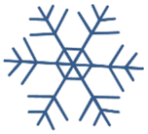	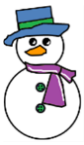	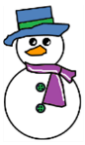	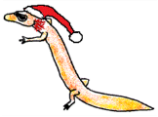	= _____

= _____ = _____ = _____ = _____

Free Math sheets, Math games and Math help
MATH-SALAMANDERS.COM

Name Date

CHRISTMAS SQUARE ADDING PUZZLE 5 ANSWERS

Each picture below has a value shown in the boxes below.

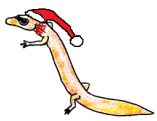 50

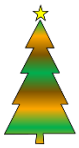 20

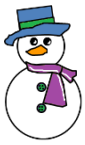 40

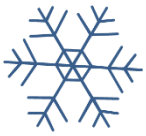 30

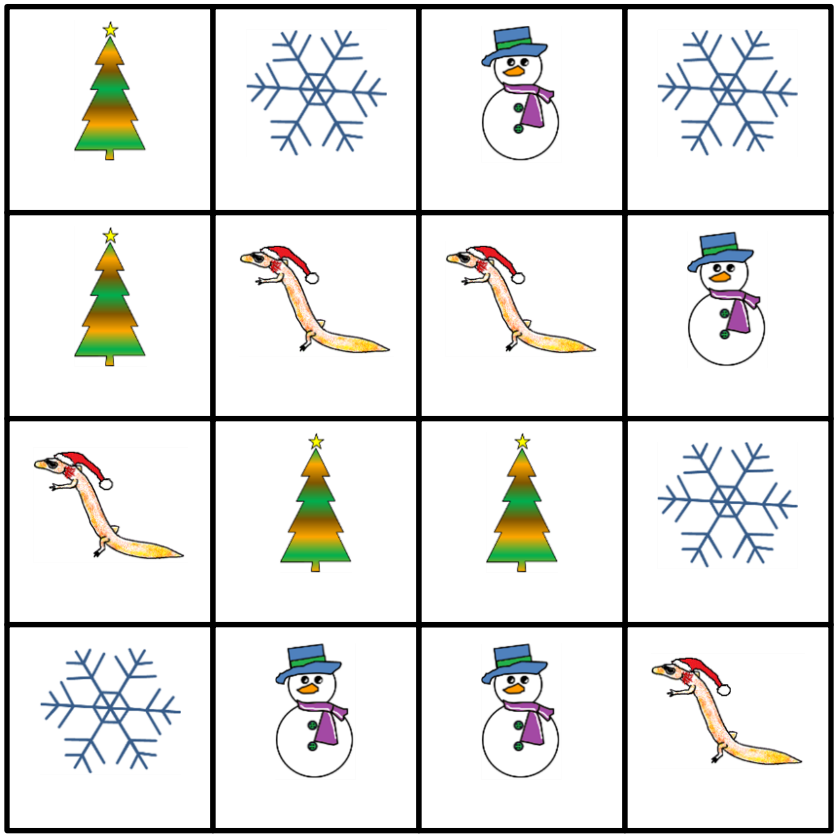

Work out the total of each horizontal and vertical line of the puzzle.

= 120

= 160

= 120

= 160

= 120 = 140 = 150 = 150

Free Math sheets, Math games and Math help
MATH-SALAMANDERS.COM