Name Date

CHRISTMAS SQUARE ADDING PUZZLE 7

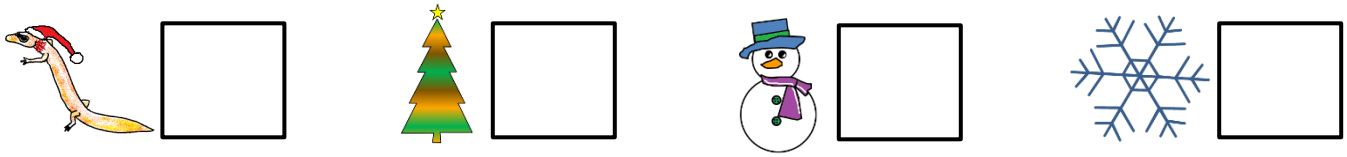

Each picture below has a missing value between 1 and 6.

Work out the total of each picture, given the totals of the horizontal and vertical lines of the puzzle.

Fill in the boxes above with the correct numbers.

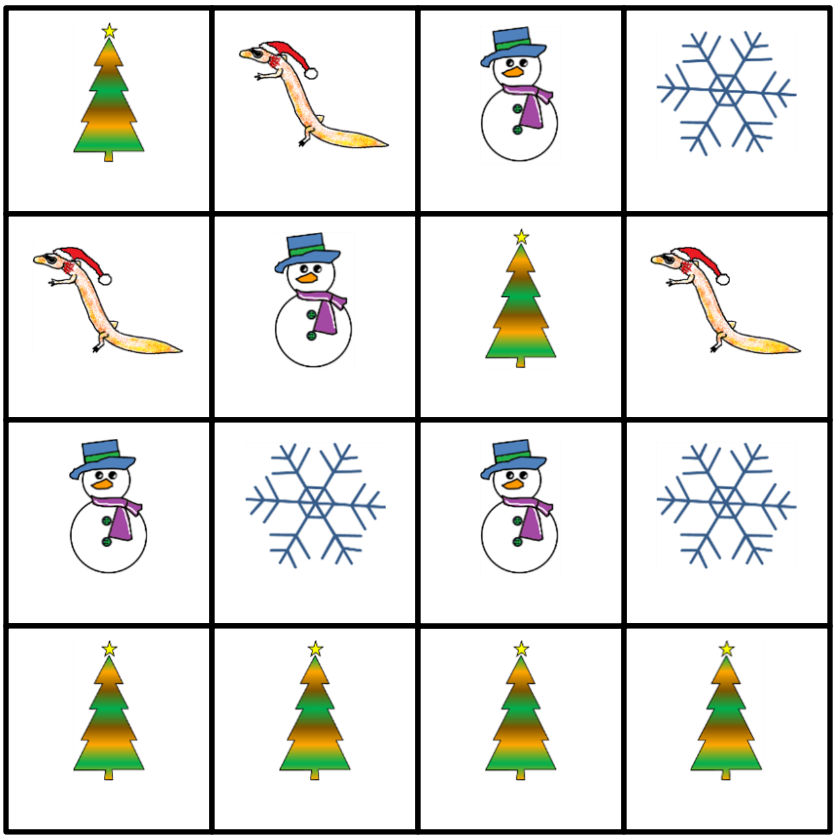

= 18

= 19

= 14

= 24

= 20 = 18 = 18 = 19

Free Math sheets, Math games and Math help
MATH-SALAMANDERS.COM

Name Date

CHRISTMAS SQUARE ADDING PUZZLE 7 ANSWERS

Each picture below has a missing value between 1 and 6.

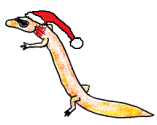 5

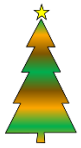 6

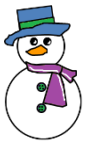 3

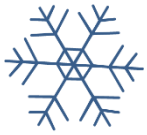 4

Work out the total of each picture, given the totals of the horizontal and vertical lines of the puzzle.

Fill in the boxes above with the correct numbers.

				= 18
				= 19
				= 14
				= 24
= 20	= 18	= 18	= 19	